Counting 1 - 10

Name _____

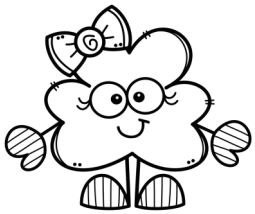

Sweet Shamrock

Ten Frames

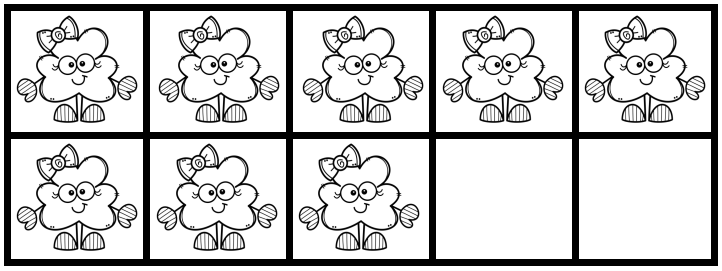

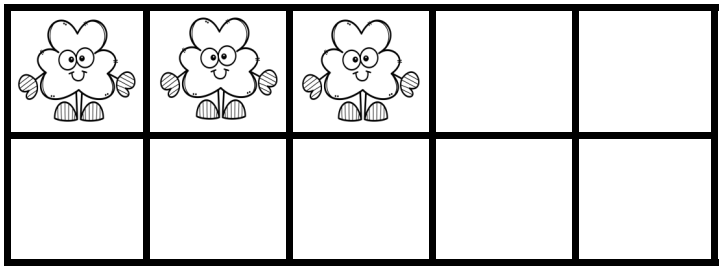

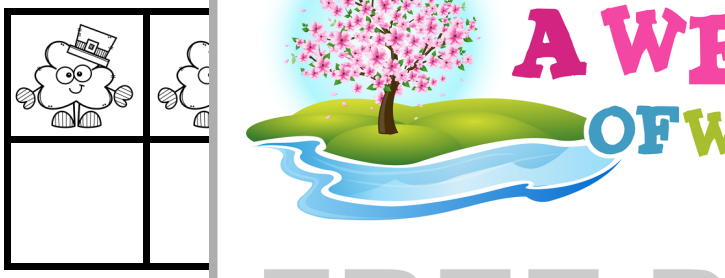

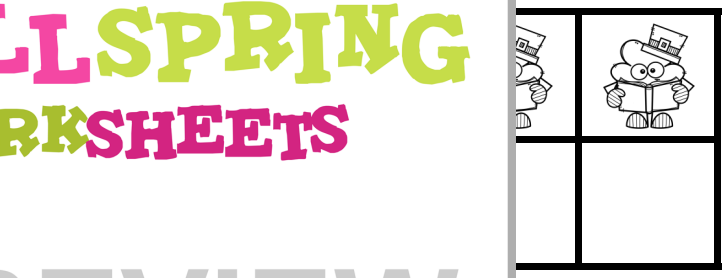

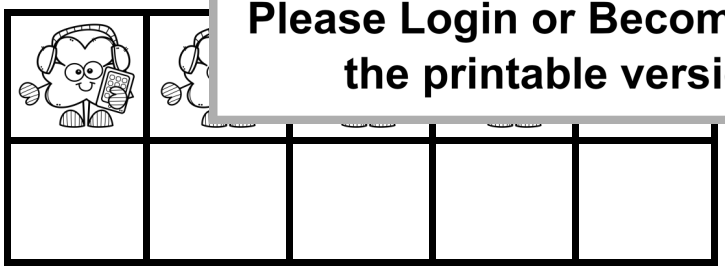

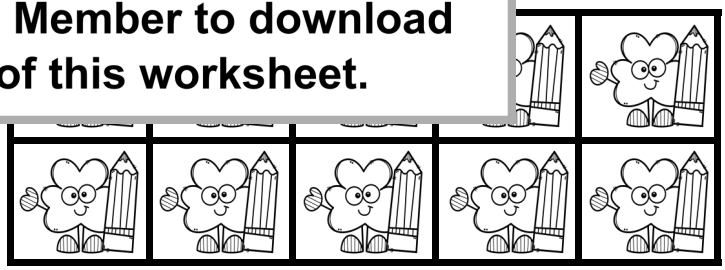

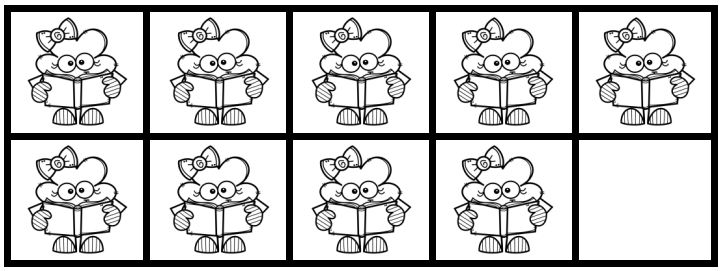

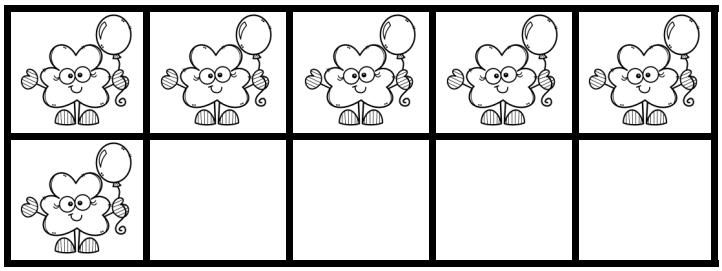

Count the shamrocks in each set of ten frames and write how many on the lines.

A WELLSPRING OF WORKSHEETS

FREE PREVIEW

Please Login or Become a Member to download the printable version of this worksheet.