Name _____

Valentine Math - Cupid Graphing

Throw a dice and color in the graph. Write how many. Color the pictures.

Count and write how many:

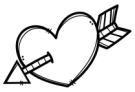
_____
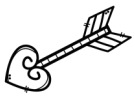
_____
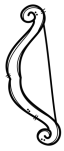
_____
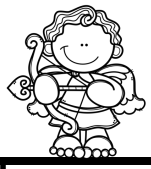
_____

A WELLSPRING OF WORKSHEETS
FREE PREVIEW
Please Login or Become a Member to download the printable version of this worksheet.

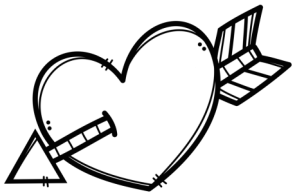
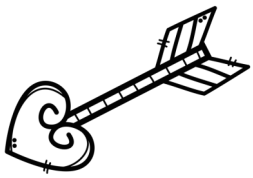
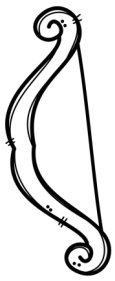
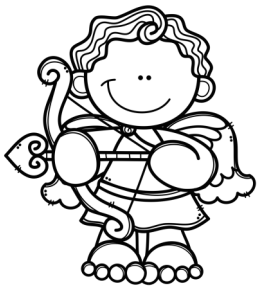

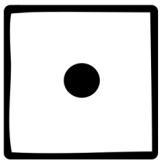
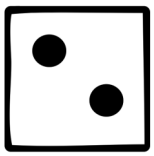
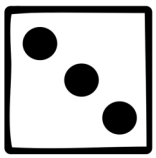
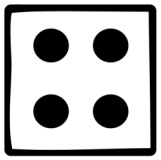

© www.awellspringofworksheets.com

K.CC.A.3, K.CC.B.4, K.CC.B.5

Graphics by Creative Clips