Name _____

Fractions with Pattern Blocks - Double Hexagons

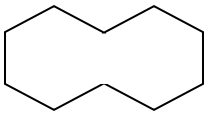

Using pattern blocks, solve the problems below.

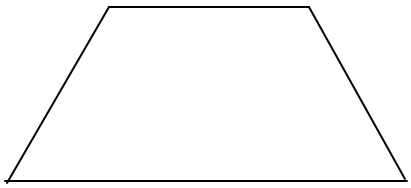

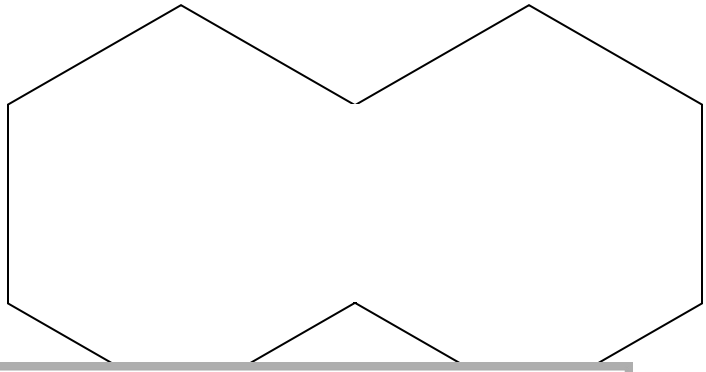

How m

Draw th

Each tr

FREE PREVIEW

Please Login or Become a Member to download the printable version of this worksheet.

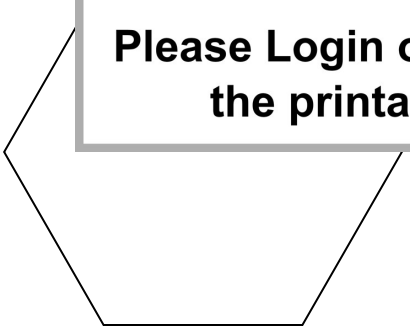

hexagon

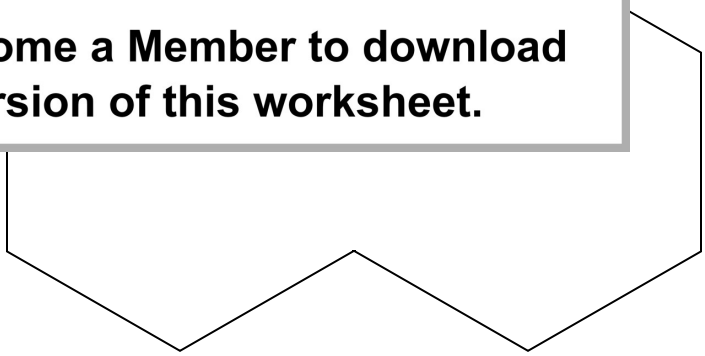

double hexagon

How many hexagons make one whole double hexagon? _____

Draw the fractional parts.

Each hexagon is —— of the whole double hexagon.

Name _____

Fractions with Pattern Blocks - Double Hexagons

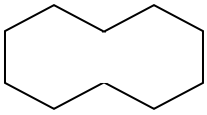

Using pattern blocks, solve the problems below.

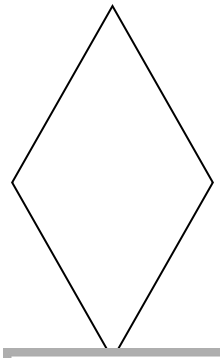

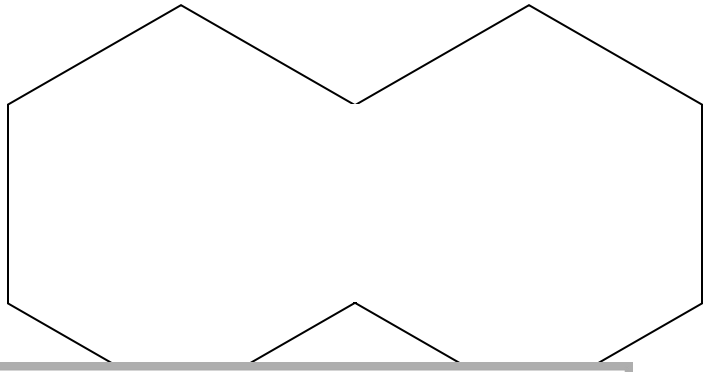

How m

Draw th

Each rh

FREE PREVIEW

Please Login or Become a Member to download the printable version of this worksheet.

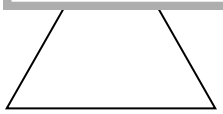

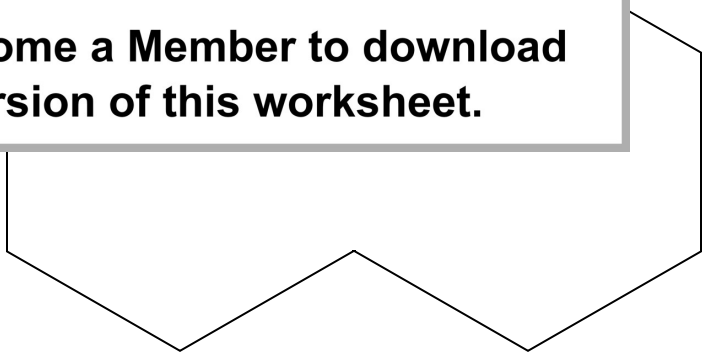

triangle

double hexagon

How many triangles make one whole double hexagon? _____

Draw the fractional parts.

Each triangle is —— of the whole double hexagon.

Name _____

Fractions with Pattern Blocks - Double Hexagons **Answer Sheet**

Using pattern blocks, solve the problems below.

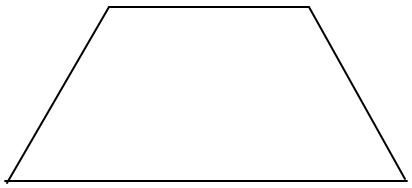

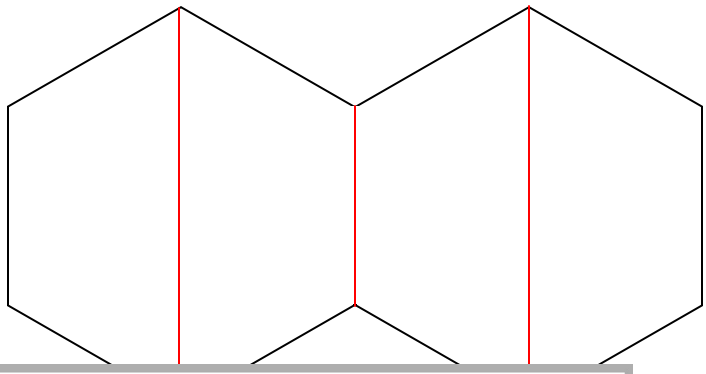

How m

Draw th

Each tr

4

A WELLSPRING OF WORKSHEETS

FREE PREVIEW

Please Login or Become a Member to download the printable version of this worksheet.

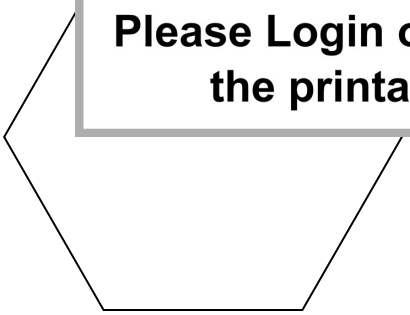

hexagon

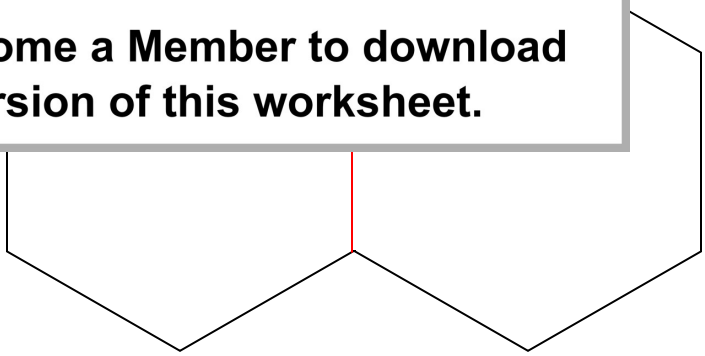

double hexagon

How many hexagons make one whole double hexagon? 2

Draw the fractional parts.

Each hexagon is $\frac{1}{2}$ of the whole double hexagon.

Name _____

Fractions with Pattern Blocks - Double Hexagons **Answer Sheet**

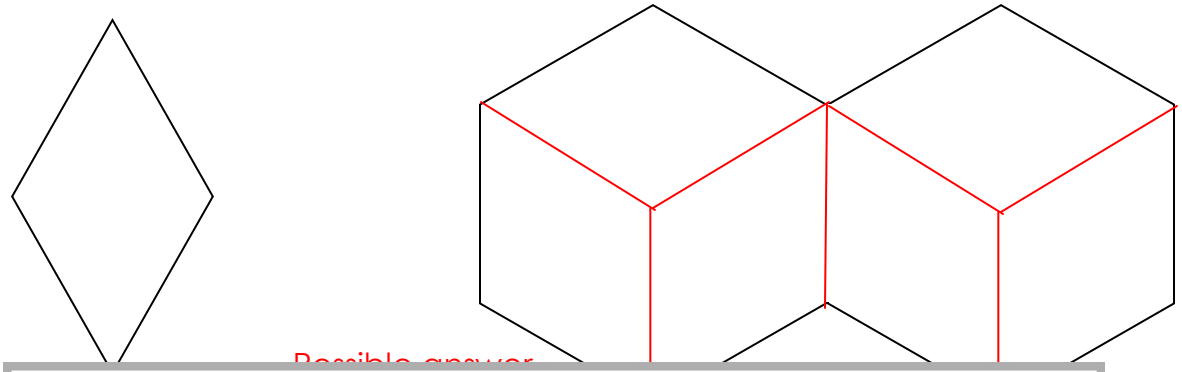

Using pattern blocks, solve the problems below.

Possible answer

How m

Draw th

Each rh

A WELLSPRING OF WORKSHEETS

FREE PREVIEW

Please Login or Become a Member to download the printable version of this worksheet.

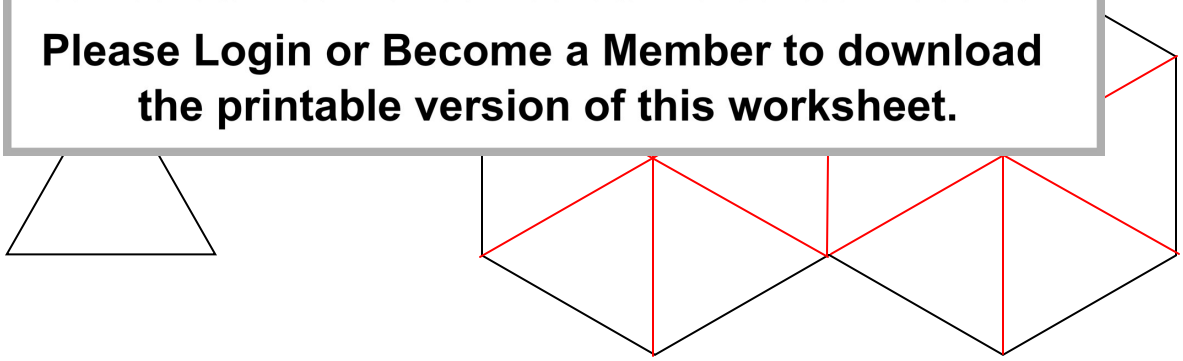

triangle

double hexagon

How many triangles make one whole double hexagon? 12

Draw the fractional parts.

Each triangle is $\frac{1}{12}$ of the whole double hexagon.