Name _____

Telling Time to the Hour #3 - 16 Square Clocks

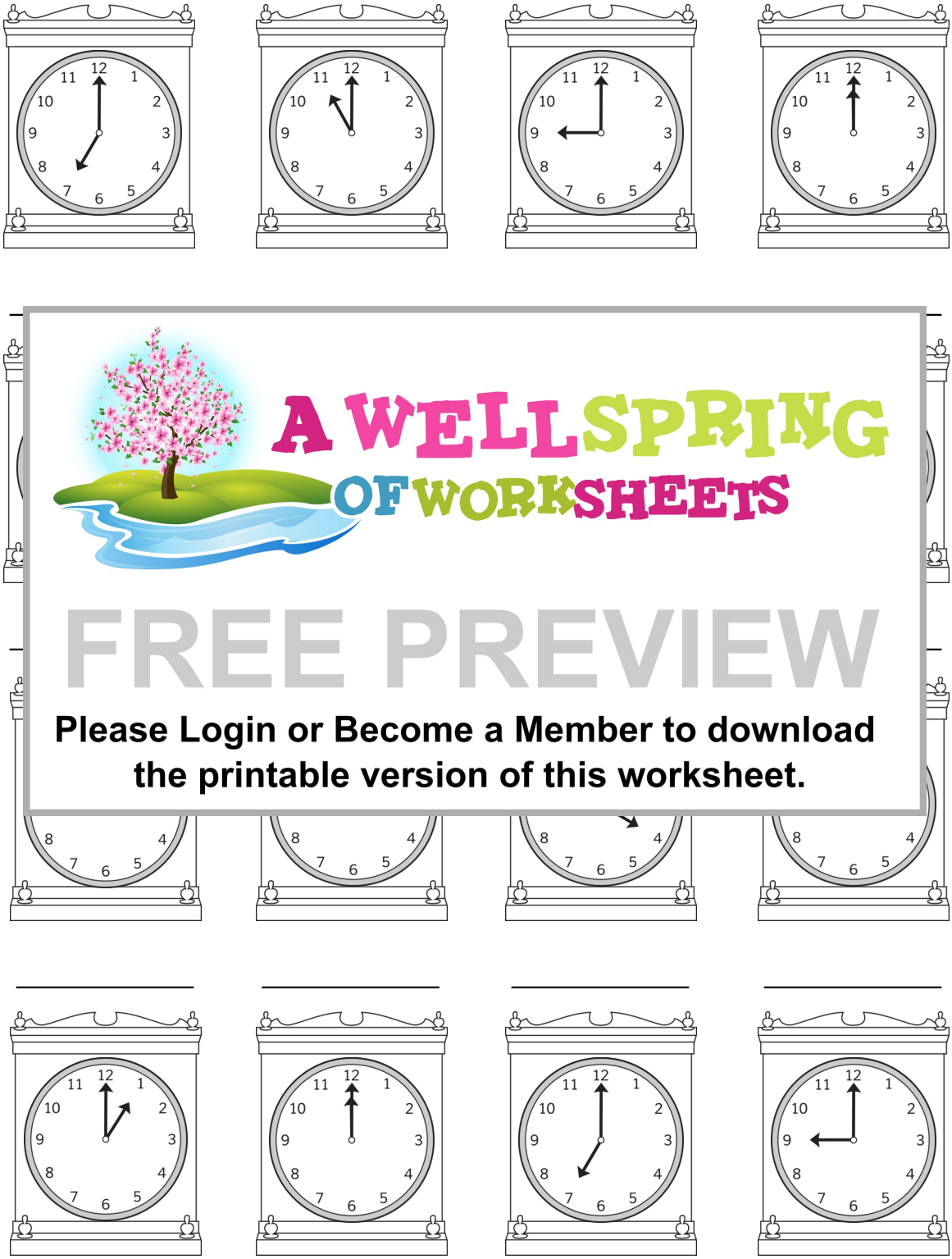

Write the time on the clock faces on the lines.

FREE PREVIEW

Please Login or Become a Member to download the printable version of this worksheet.

Name _____

Telling Time to the Hour #3 - 16 Square Clocks **Answer Sheet**

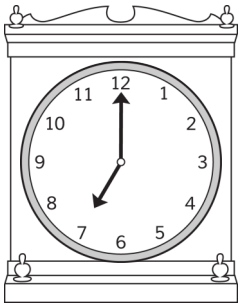

Write the time on the clock faces on the lines.

7:00

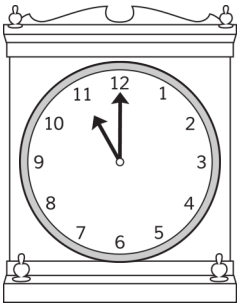

11:00

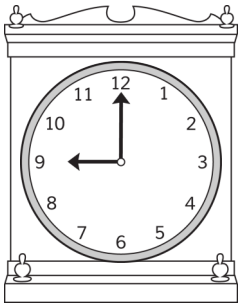

9:00

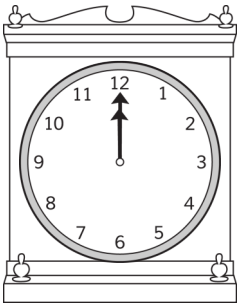

12:00

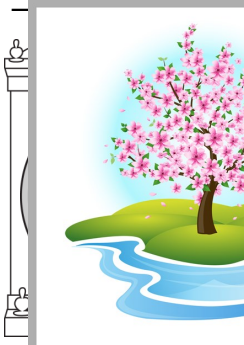

10:00

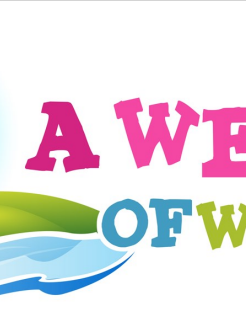

3:00

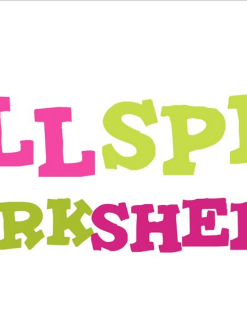

4:00

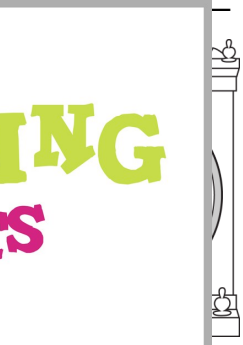

2:00

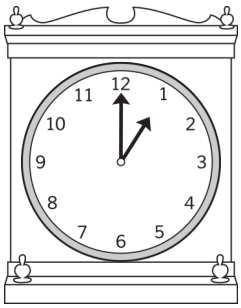

1:00

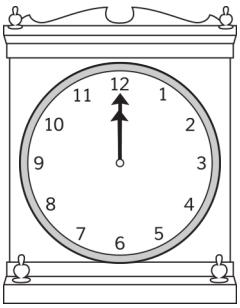

12:00

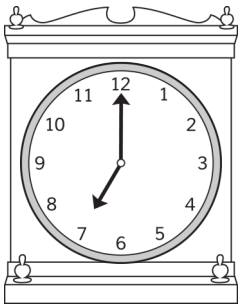

7:00

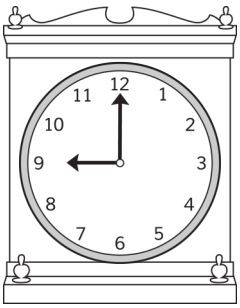

9:00

A WELLSPRING OF WORKSHEETS

FREE PREVIEW

Please Login or Become a Member to download the printable version of this worksheet.