Name _____

Telling Time to the Hour #2 - 12 Alarm Clocks

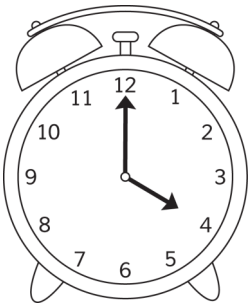

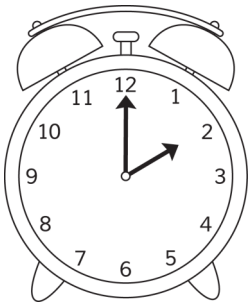

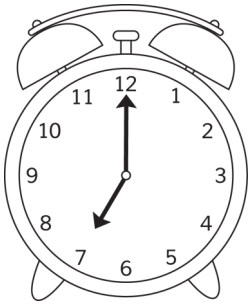

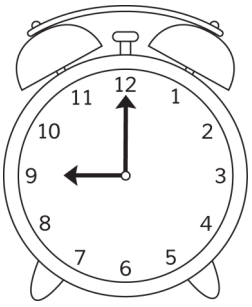

Write the time on the clock faces on the lines.

_____ _____ _____ _____

A WELLSPRING OF WORKSHEETS

FREE PREVIEW

Please Login or Become a Member to download the printable version of this worksheet.

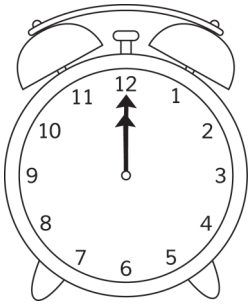

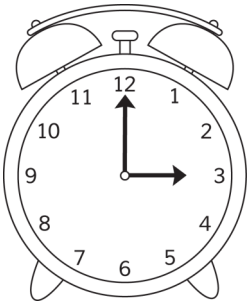

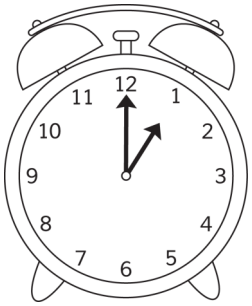

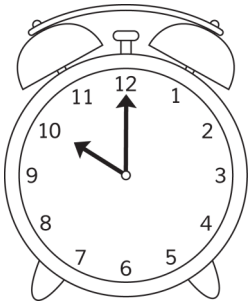

_____ _____ _____ _____

Name _____

Telling Time to the Hour #2 - 12 Alarm Clocks **Answer Sheet**

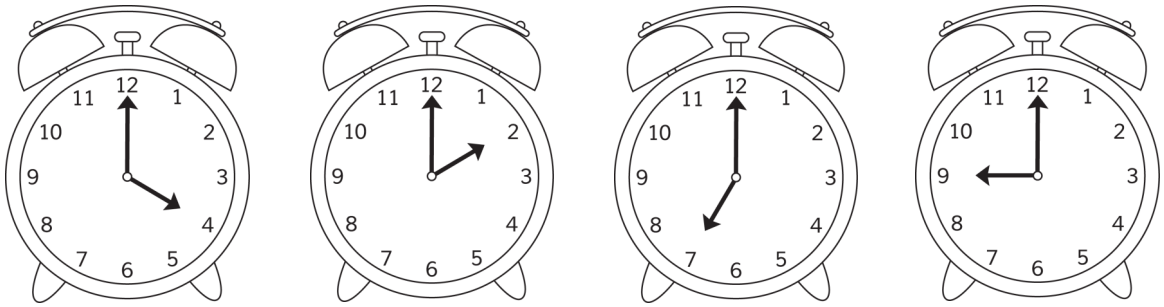

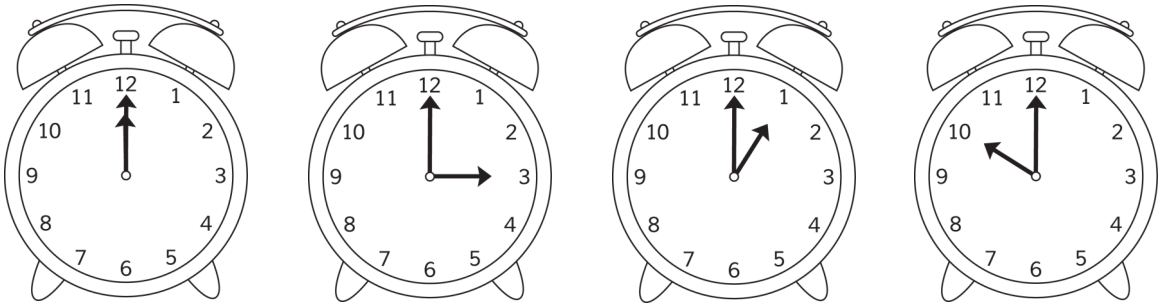

Write the time on the clock faces on the lines.

A WELLSPRING OF WORKSHEETS

FREE PREVIEW

Please Login or Become a Member to download the printable version of this worksheet.

12:00 3:00 1:00 10:00