Name _____

Telling Time to the Hour #1 - 9 Round Clocks

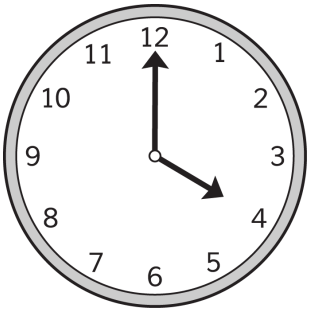

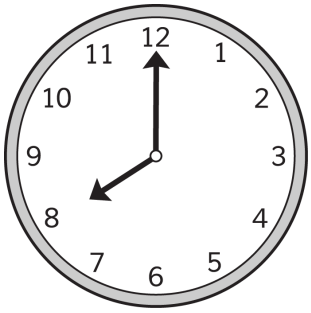

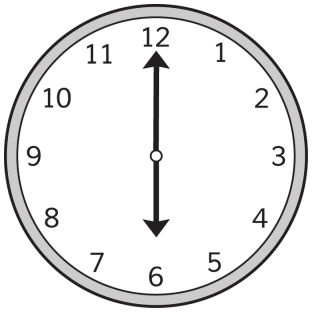

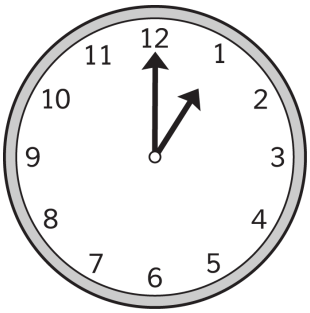

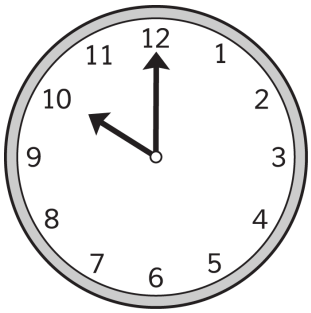

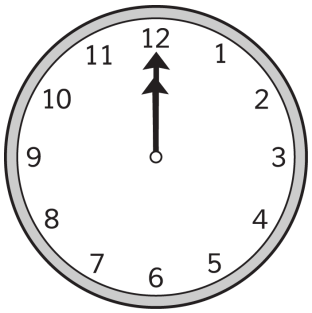

Write the time on the clock faces on the lines.

A WELLSPRING OF WORKSHEETS

FREE PREVIEW

Please Login or Become a Member to download the printable version of this worksheet.

___ : 0 0 ___ : 0 0 ___ : 0 0

Name _____

Telling Time to the Hour #1 - 9 Round Clocks **Answer Sheet**

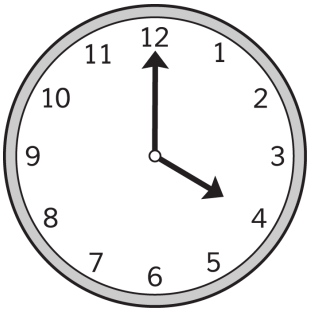

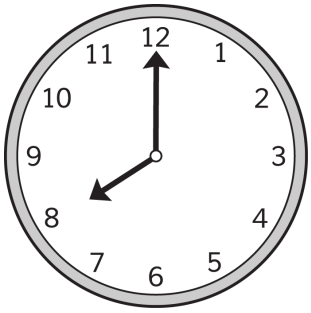

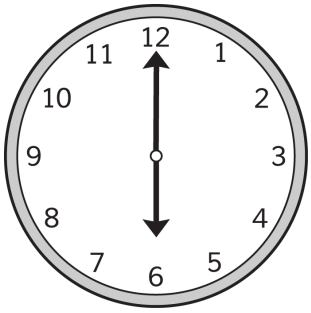

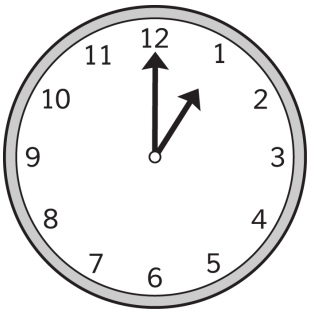

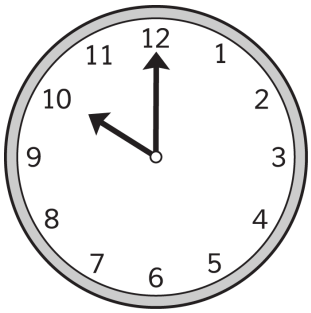

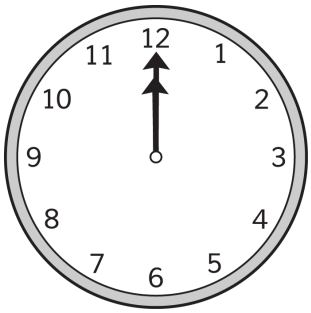

Write the time on the clock faces on the lines.

FREE PREVIEW

Please Login or Become a Member to download the printable version of this worksheet.

1 :00 10 :00 12 :00