Name _____

Telling Time to the Hour #1 - 16 Square Clocks

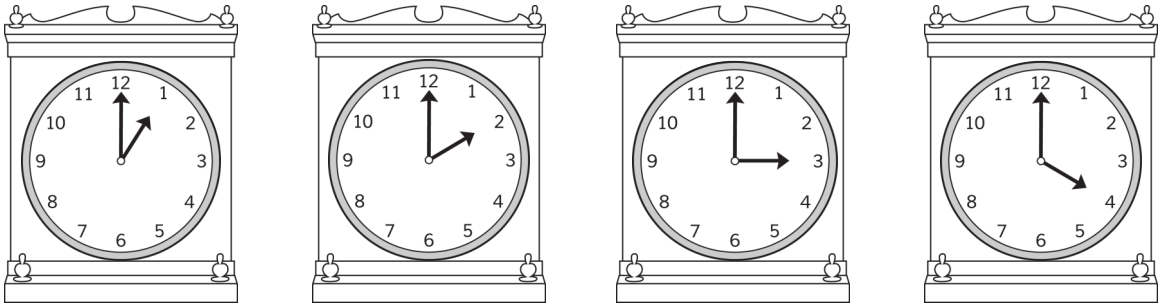

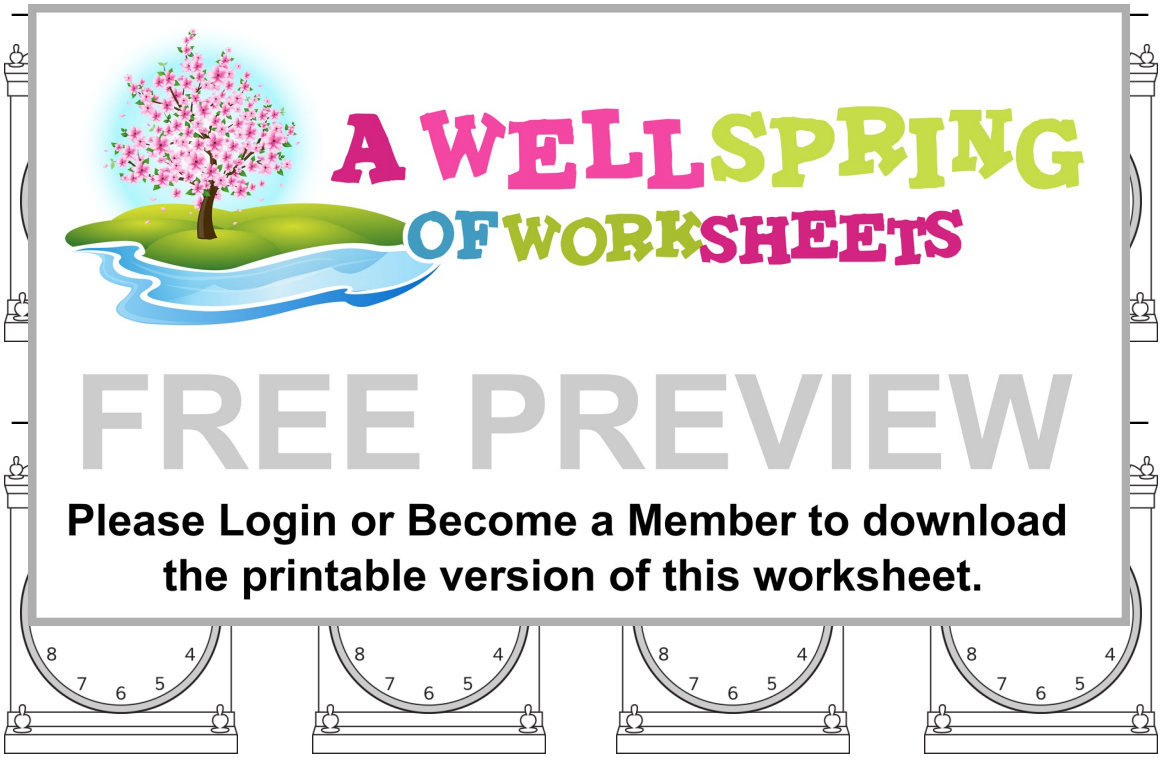

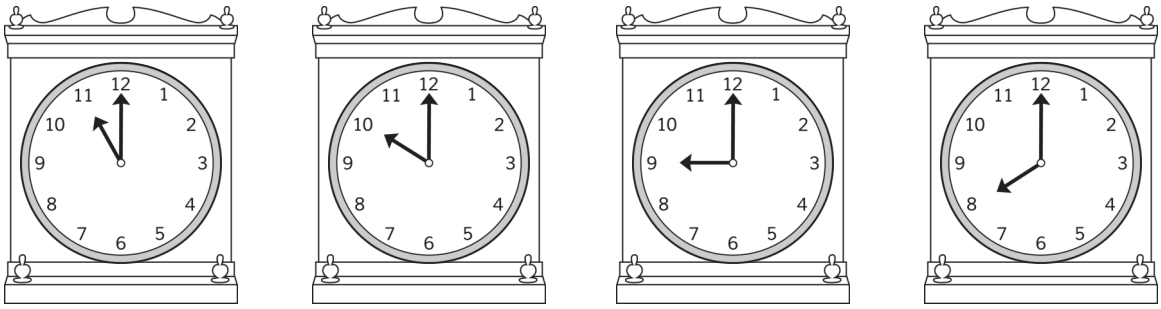

Write the time on the clock faces on the lines.

_____ _____ _____ _____

_____ _____ _____ _____

A WELLSPRING OF WORKSHEETS

FREE PREVIEW

Please Login or Become a Member to download the printable version of this worksheet.

Name _____

Telling Time to the Hour #1 - 16 Square Clocks **Answer Sheet**

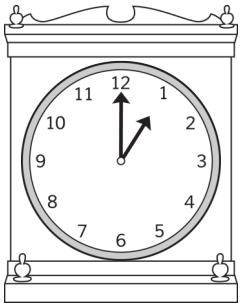

Write the time on the clock faces on the lines.

1:00

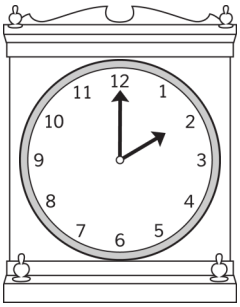

2:00

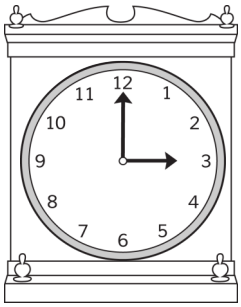

3:00

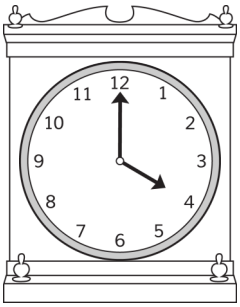

4:00

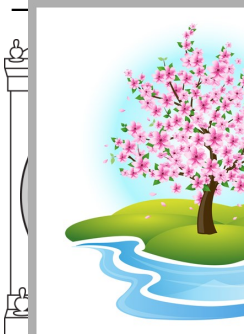

9:00

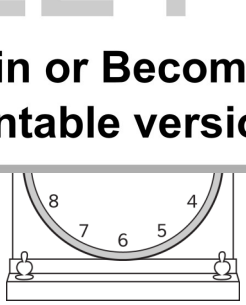

10:00

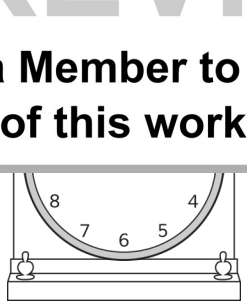

11:00

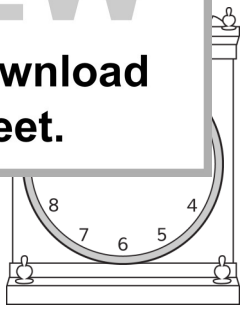

12:00

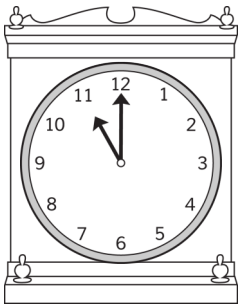

11:00

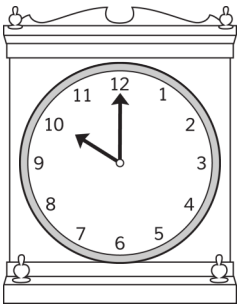

10:00

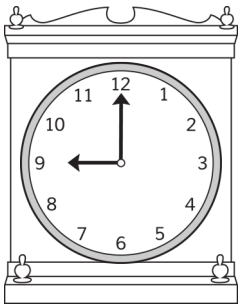

9:00

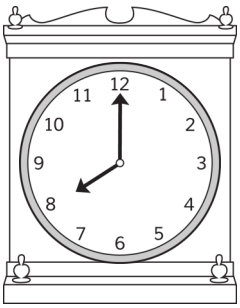

8:00

A WELLSPRING OF WORKSHEETS

FREE PREVIEW

Please Login or Become a Member to download the printable version of this worksheet.