Name _____

Telling Time to the Hour #1 - 12 Alarm Clocks

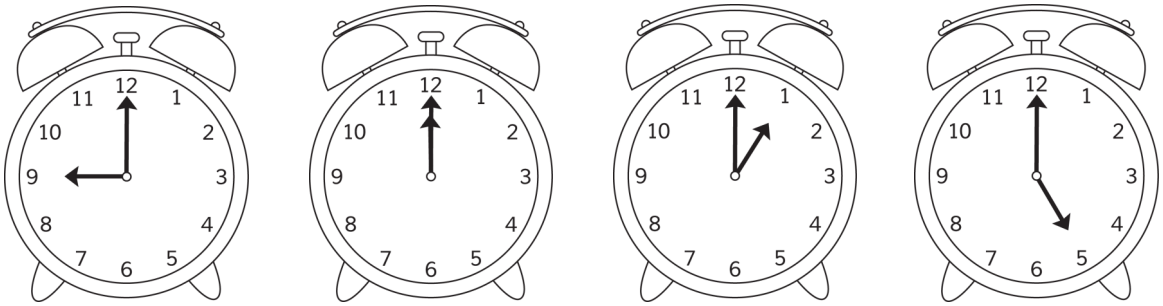

Write the time on the clock faces on the lines.

_____ _____ _____ _____

A WELLSPRING OF WORKSHEETS

FREE PREVIEW

Please Login or Become a Member to download the printable version of this worksheet.

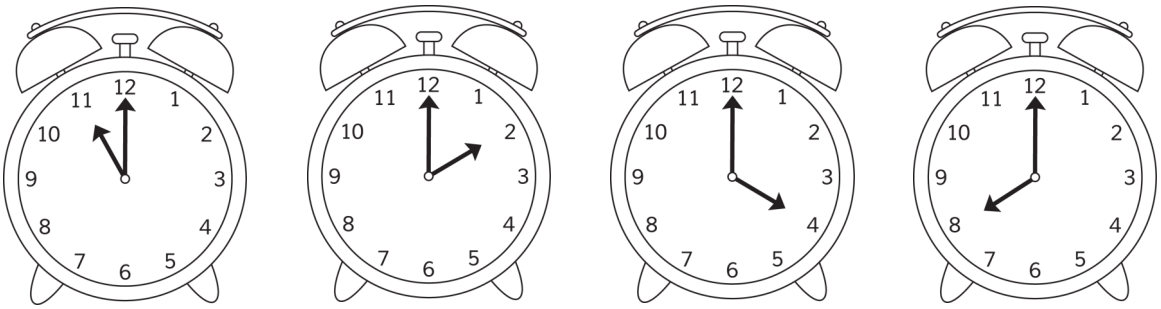

_____ _____ _____ _____

Name _____

Telling Time to the Hour #1 - 12 Alarm Clocks **Answer Sheet**

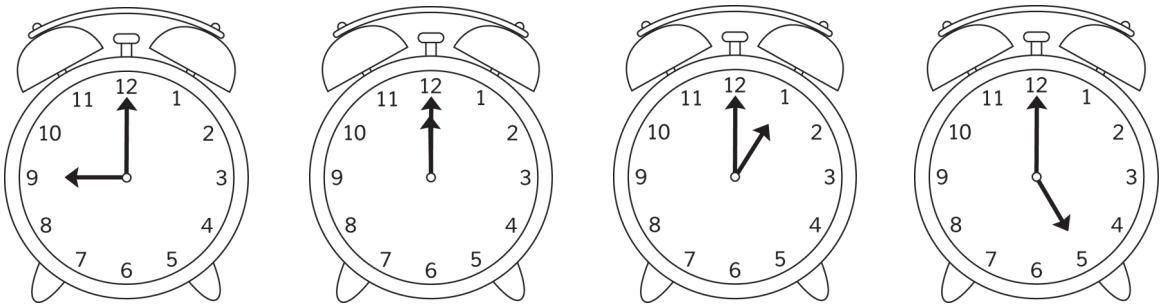

Write the time on the clock faces on the lines.

FREE PREVIEW

Please Login or Become a Member to download the printable version of this worksheet.

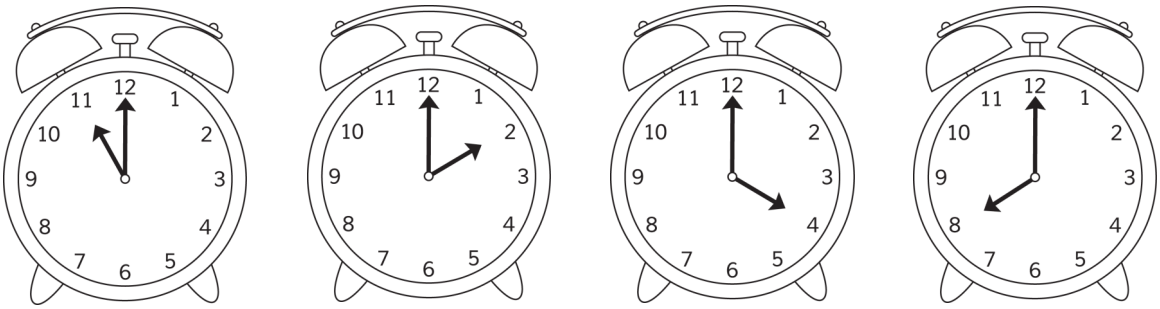

11:00 2:00 4:00 8:00

© www.awellspringofworksheets.com 1.MD.B.3