Name _____

Telling Time to the Half Hour with Big Clocks #1

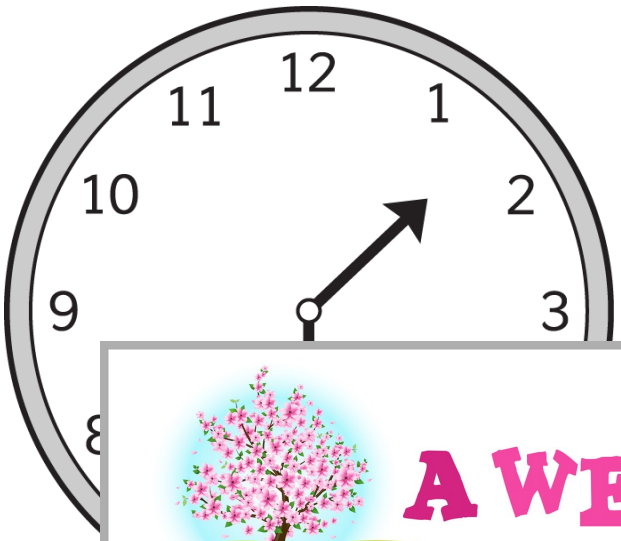

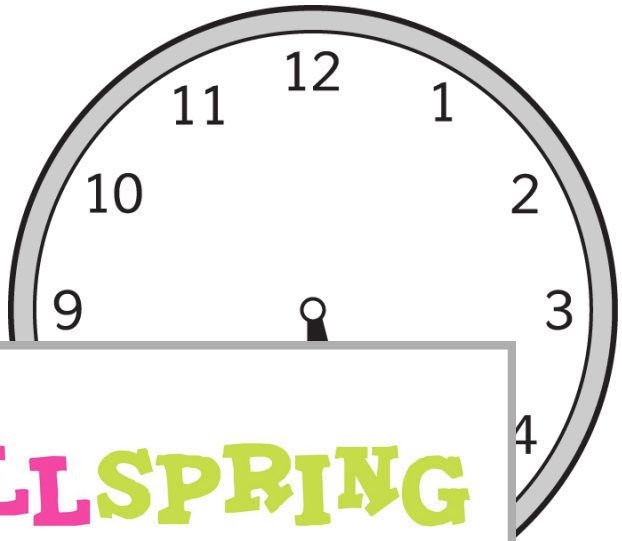

Write the time on the clock faces on each line.

_____

FREE PREVIEW

Please Login or Become a Member to download the printable version of this worksheet.

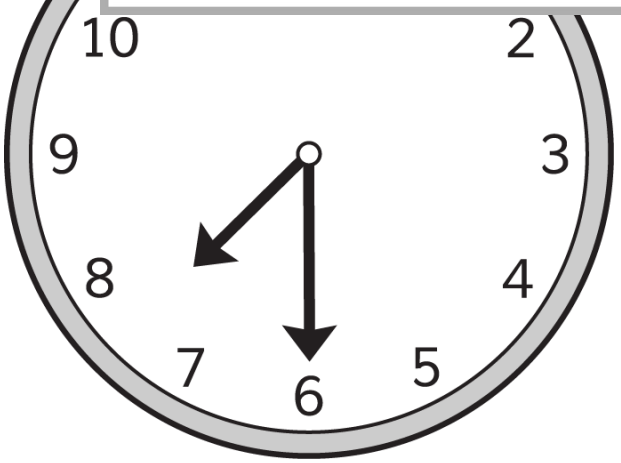

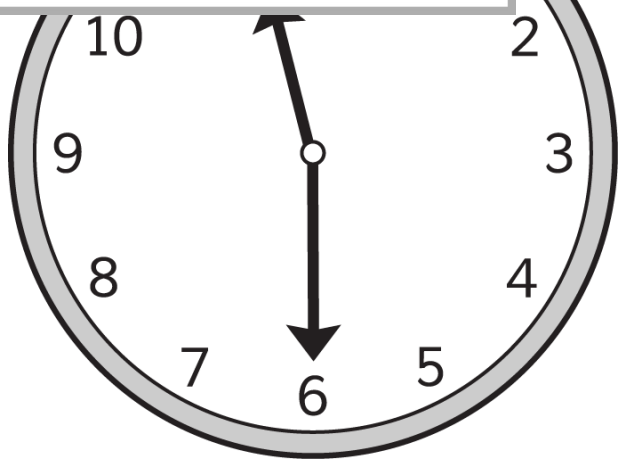

_____ _____

© www.awellspringofworksheets.com

Name _____

Telling Time to the Half Hour with Big Clocks #1 **Answer Sheet**

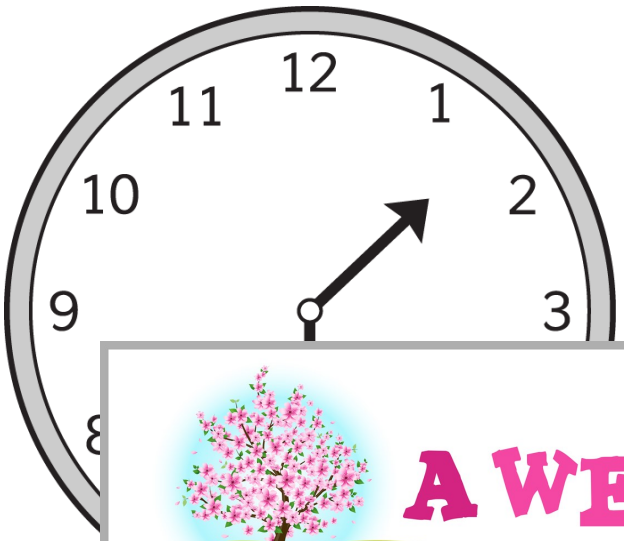

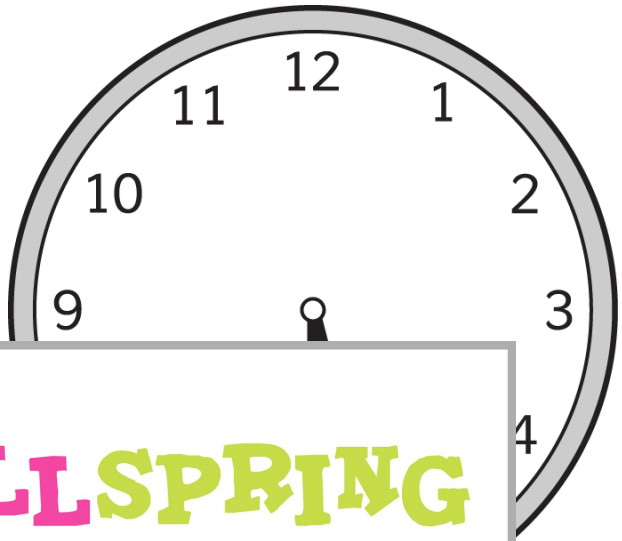

Write the time on the clock faces on each line.

FREE PREVIEW

Please Login or Become a Member to download the printable version of this worksheet.

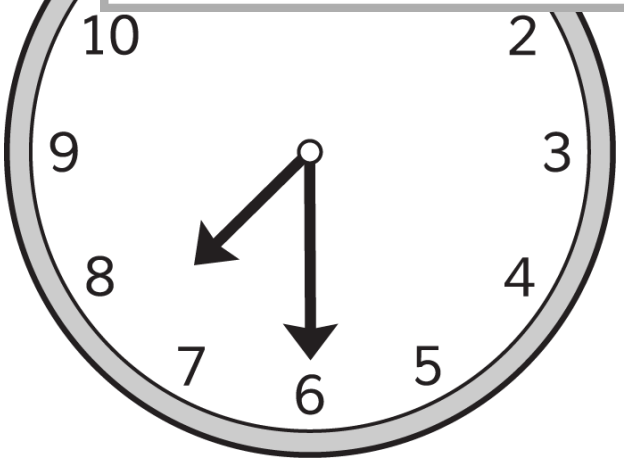

7:30

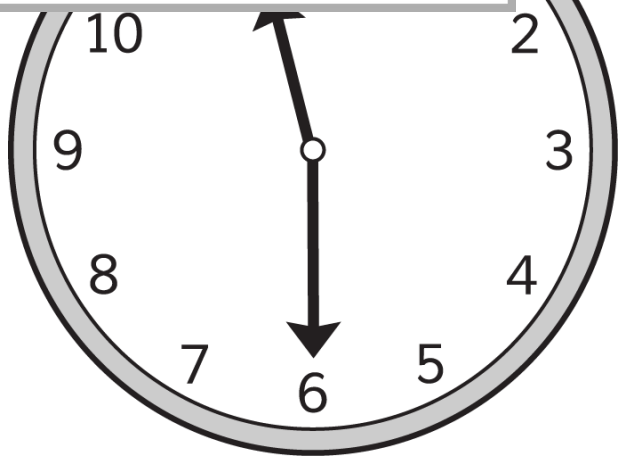

11:30

© www.awellspringofworksheets.com