Name _____

Telling Time to the Half Hour #3 - 16 Square Clocks

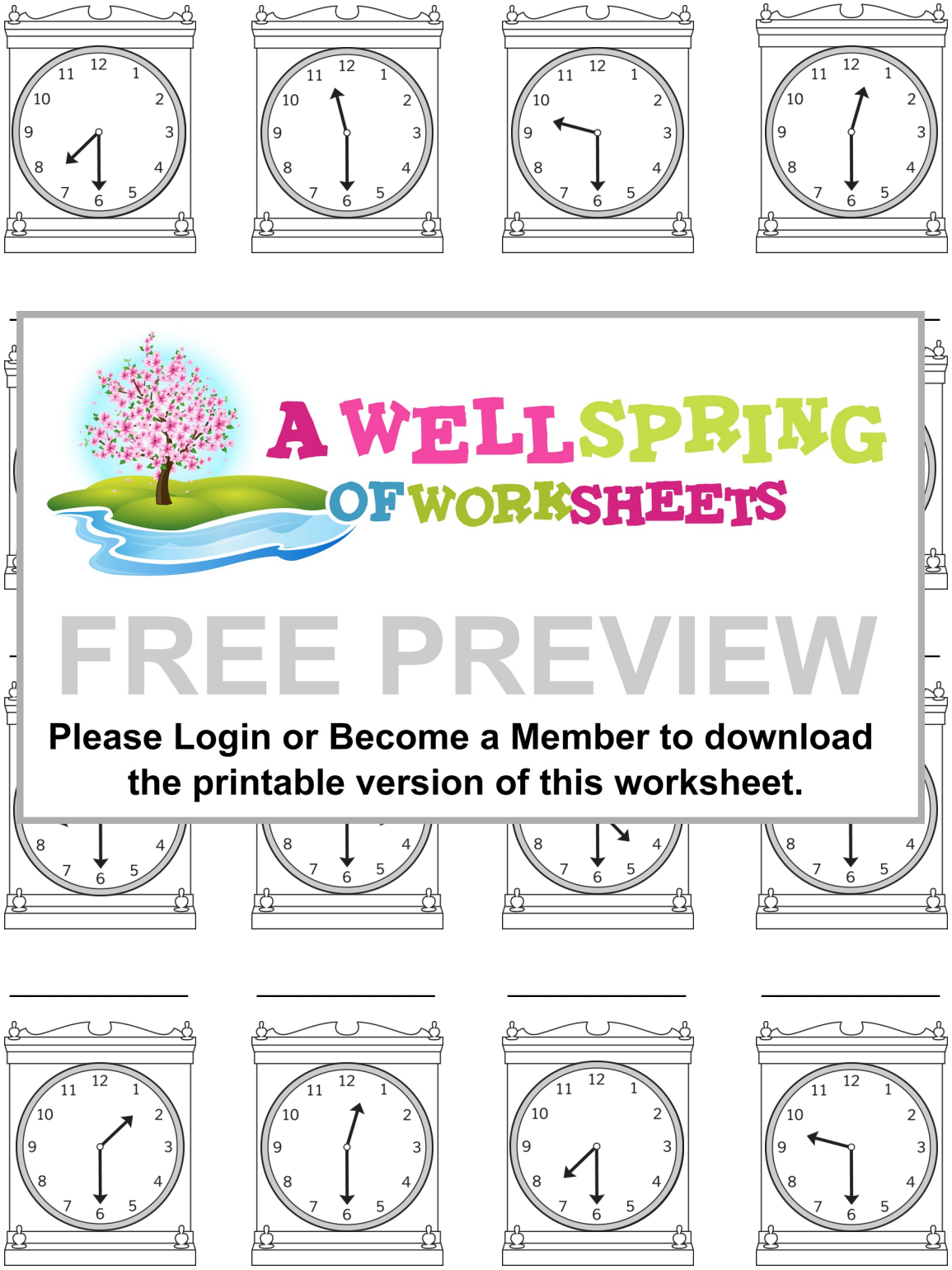

Write the time on the clock faces on the lines.

FREE PREVIEW

Please Login or Become a Member to download the printable version of this worksheet.

Name _____

Telling Time to the Half Hour #3 - 16 Square Clocks

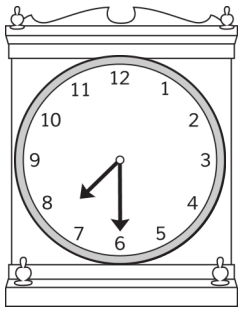

Write the time on the clock faces on the lines. **Answer Sheet**

7:30

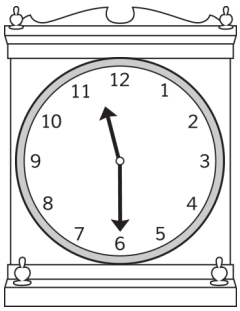

11:30

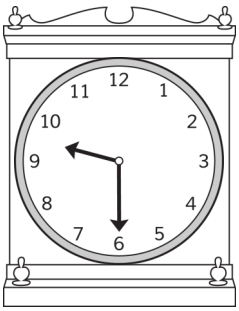

9:30

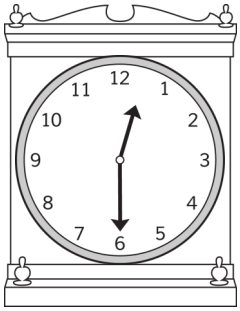

12:30

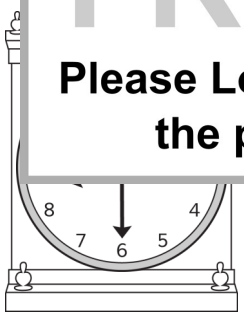

8:30

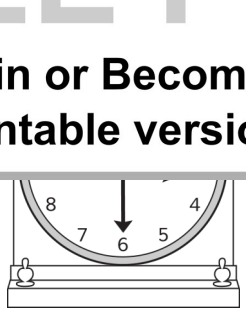

3:30

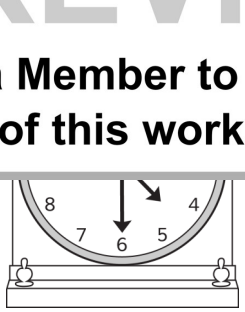

4:30

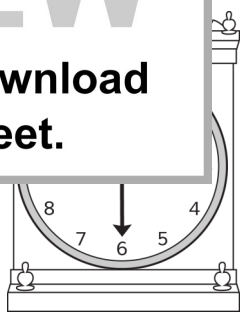

2:30

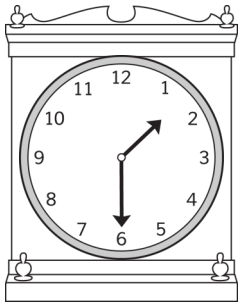

1:30

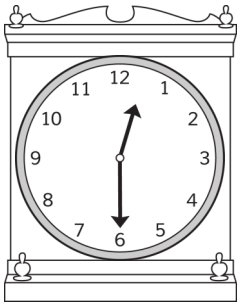

12:30

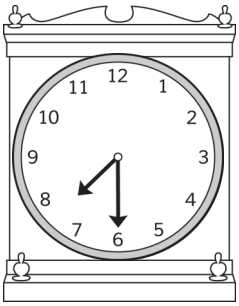

7:30

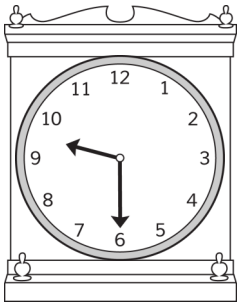

9:30

A WELLSPRING OF WORKSHEETS

FREE PREVIEW

Please Login or Become a Member to download the printable version of this worksheet.