Name _____

Telling Time to the Half Hour #3 - 12 Alarm Clocks

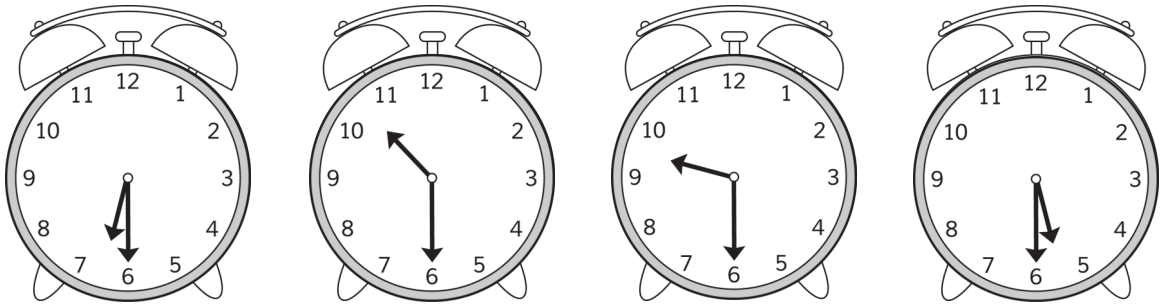

Write the times on the clock faces on the lines.

_____ _____ _____ _____

A WELLSPRING OF WORKSHEETS

FREE PREVIEW

Please Login or Become a Member to download the printable version of this worksheet.

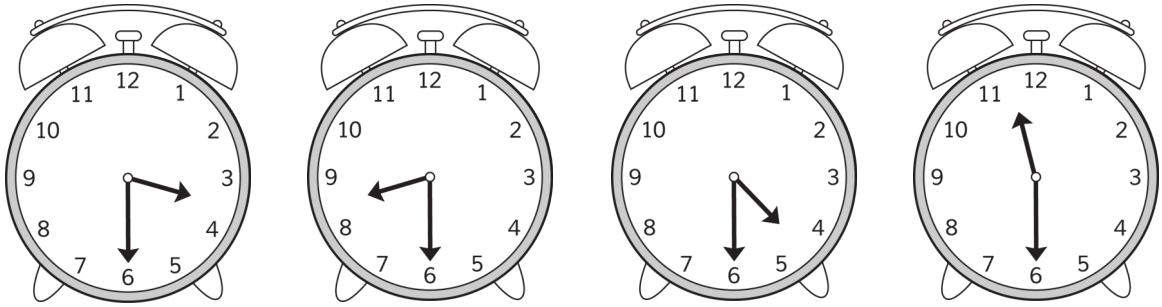

_____ _____ _____ _____

Name _____

Telling Time to the Half Hour #3 - 12 Alarm Clocks

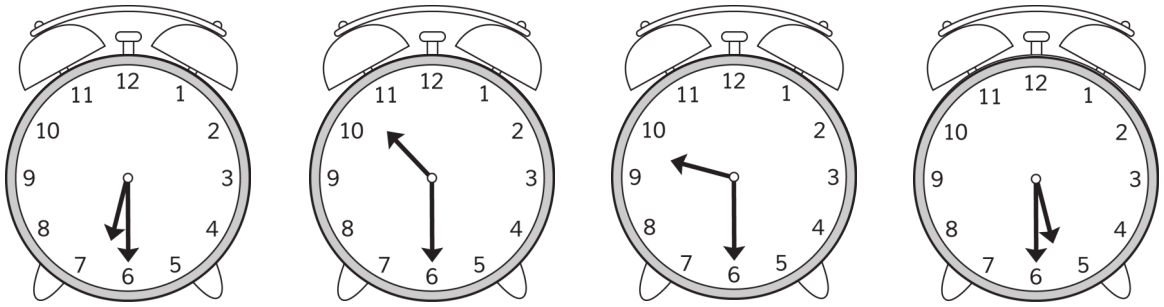

Write the times on the clock faces on the lines. **Answer Sheet**

A WELLSPRING OF WORKSHEETS

FREE PREVIEW

Please Login or Become a Member to download the printable version of this worksheet.

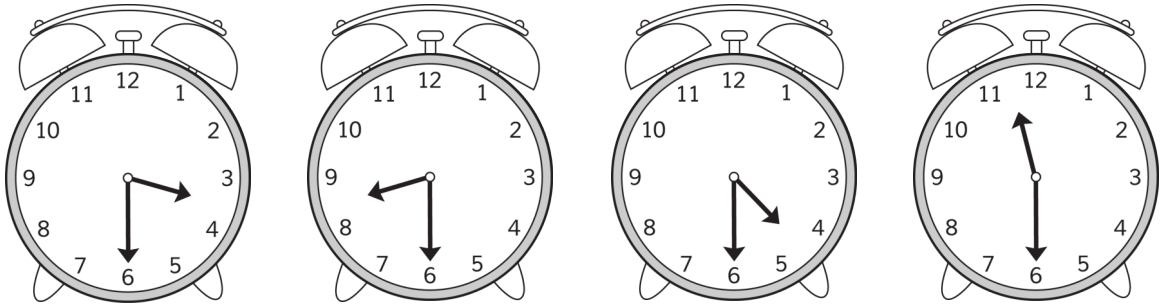

3:30 _____ 8:30 _____ 4:30 _____ 11:30 _____