Name _____

Telling Time to the Half Hour #2 - 9 Round Clocks

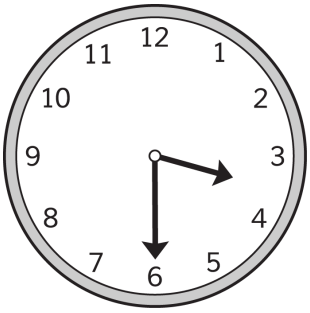

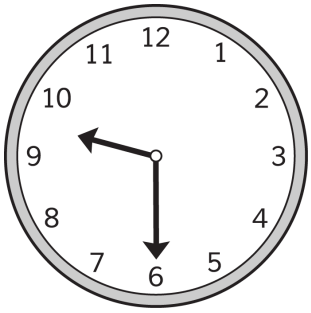

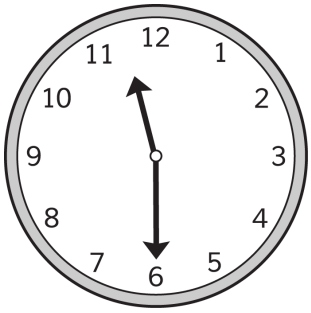

Write the time on the clock faces on the lines.

A WELLSPRING OF WORKSHEETS

FREE PREVIEW

Please Login or Become a Member to download the printable version of this worksheet.

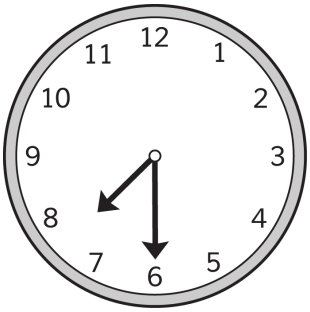

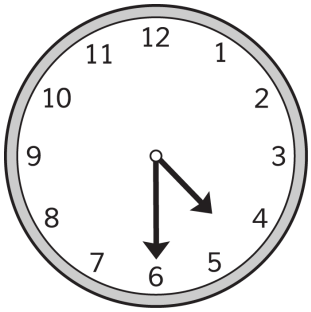

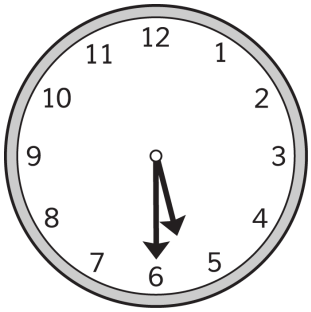

____ : _____ ____ : _____ ____ : _____

Name _____

Telling Time to the Half Hour #2 - 9 Round Clocks

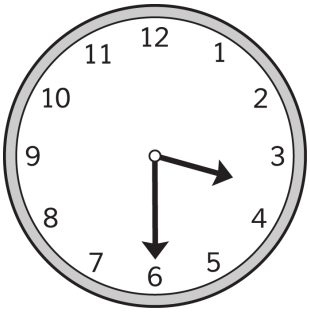

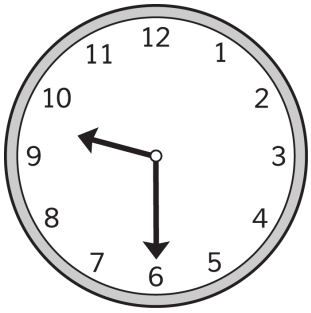

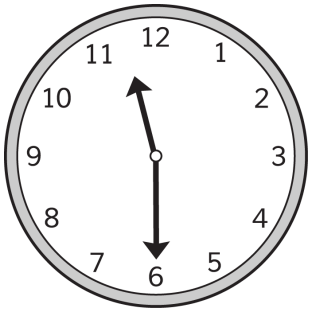

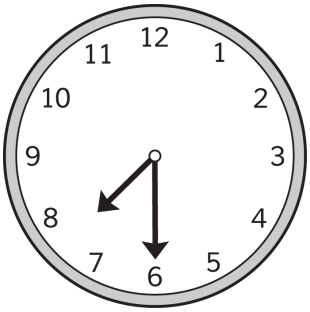

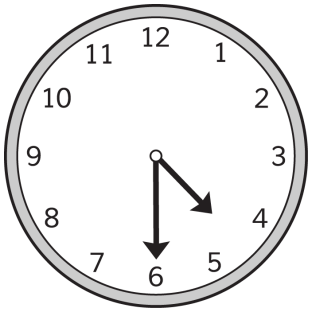

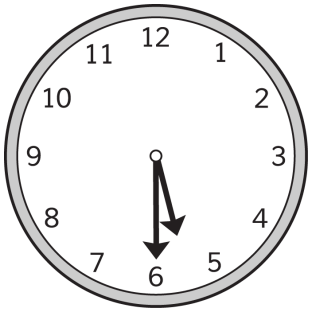

Write the time on the clock faces on the lines. **Answer Sheet**

A WELLSPRING OF WORKSHEETS

FREE PREVIEW

Please Login or Become a Member to download the printable version of this worksheet.

7 : 30 4 : 30 5 : 30