Name _____

Telling Time to the Half Hour #2 - 12 Alarm Clocks

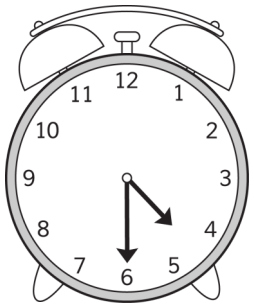

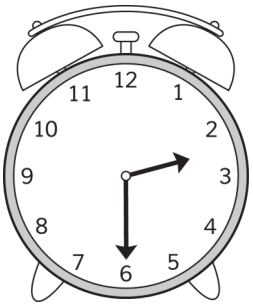

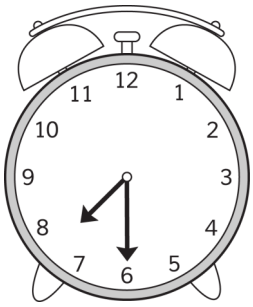

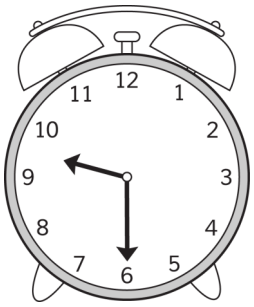

Write the time on the clock faces on the lines.

A WELLSPRING OF WORKSHEETS

FREE PREVIEW

Please Login or Become a Member to download the printable version of this worksheet.

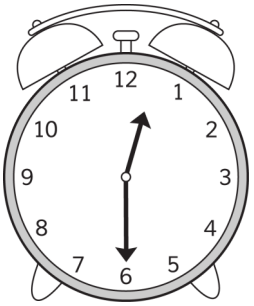
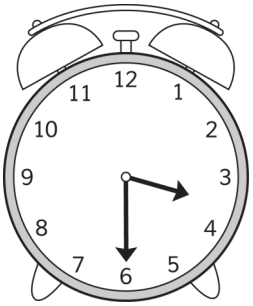
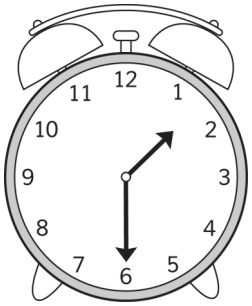
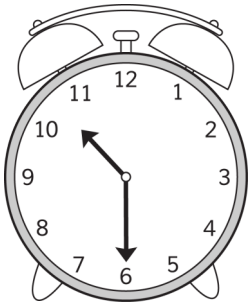

_____ _____ _____ _____

Name _____

Telling Time to the Half Hour #2 - 12 Alarm Clocks

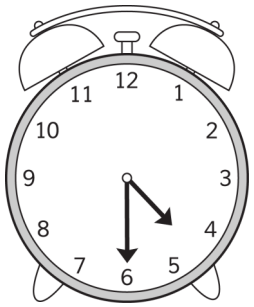

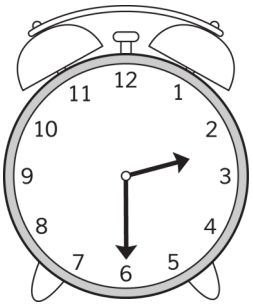

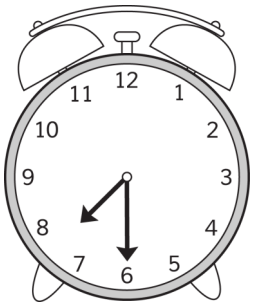

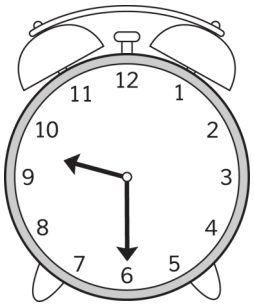

Write the time on the clock faces on the lines. **Answer Sheet**

A WELLSPRING OF WORKSHEETS

FREE PREVIEW

Please Login or Become a Member to download the printable version of this worksheet.

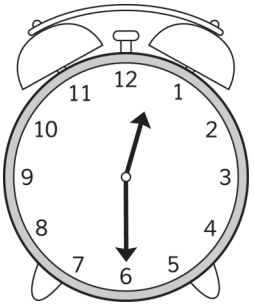
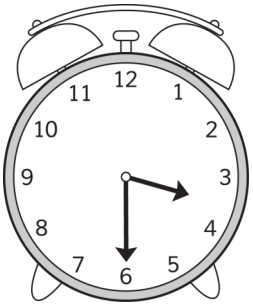
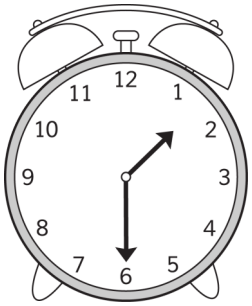
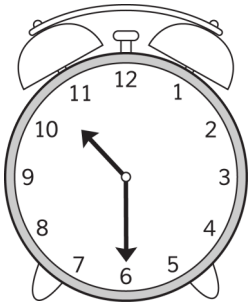

12:30 _____ 3:30 _____ 1:30 _____ 10:30 _____