Name _____

Telling Time to the Half Hour #1 - 16 Square Clocks

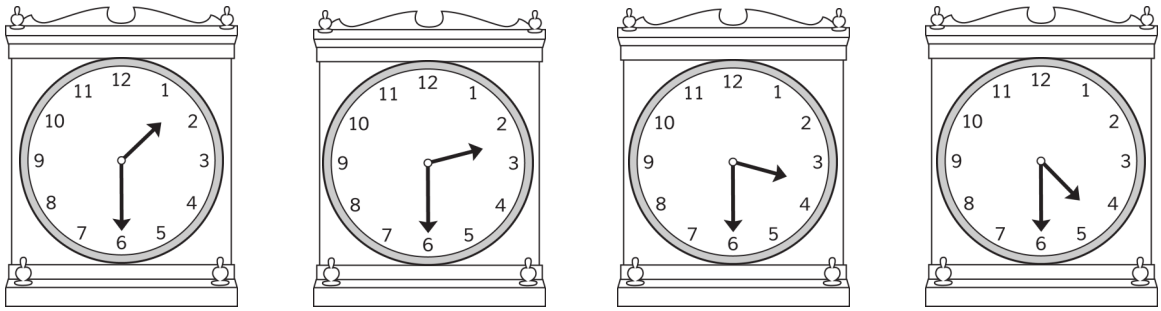

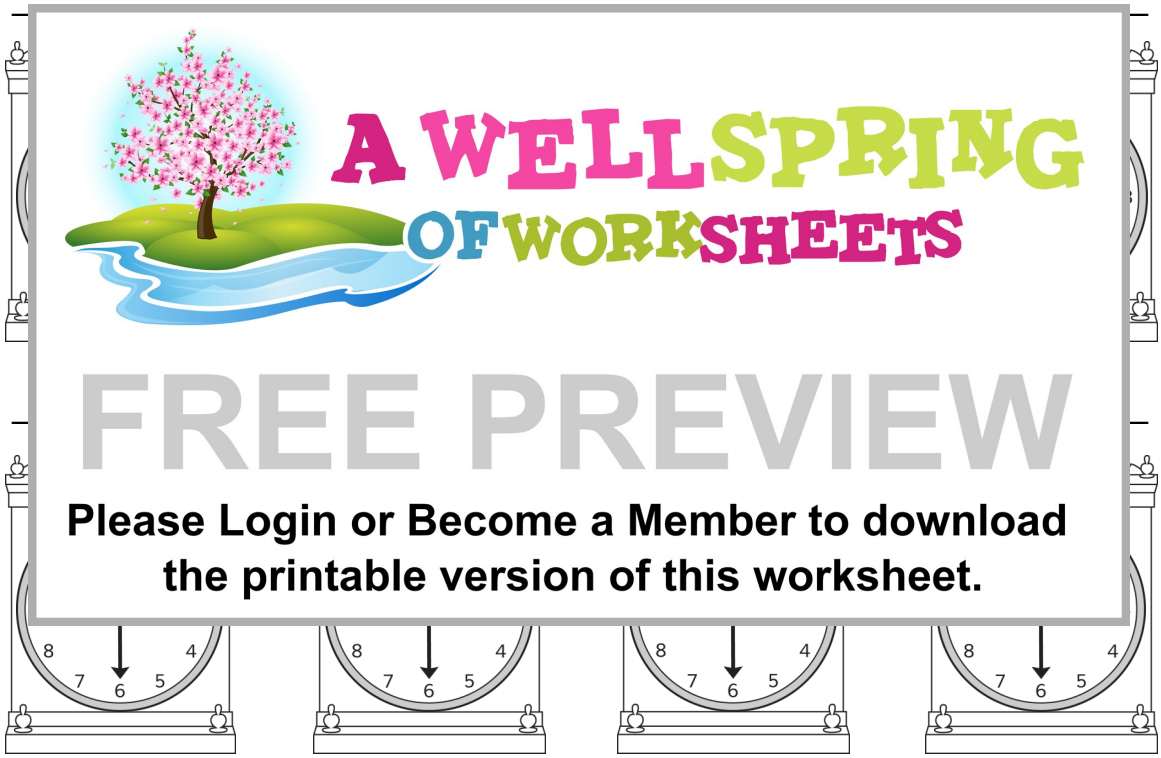

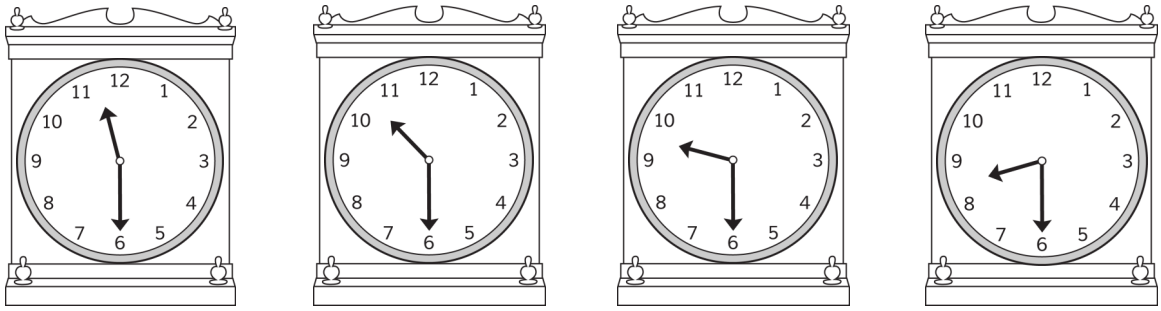

Write the time on the clock faces on the lines.

FREE PREVIEW

Please Login or Become a Member to download the printable version of this worksheet.

Name _____

Telling Time to the Half Hour #1 - 16 Square Clocks

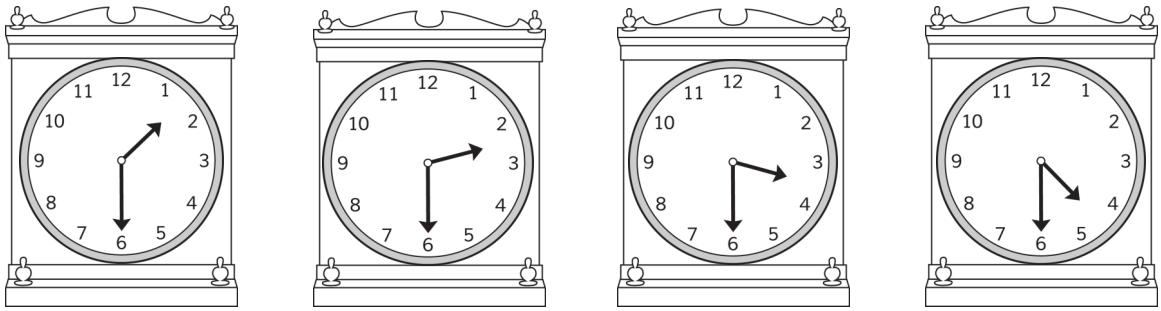

Write the time on the clock faces on the lines. **Answer Sheet**

1:30 2:30 3:30 4:30

A WELLSPRING OF WORKSHEETS

FREE PREVIEW

Please Login or Become a Member to download the printable version of this worksheet.

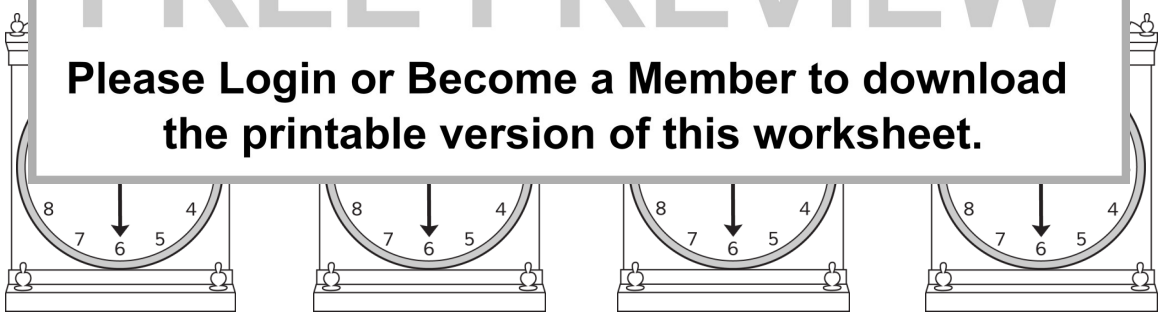

9:30 10:30 11:30 12:30

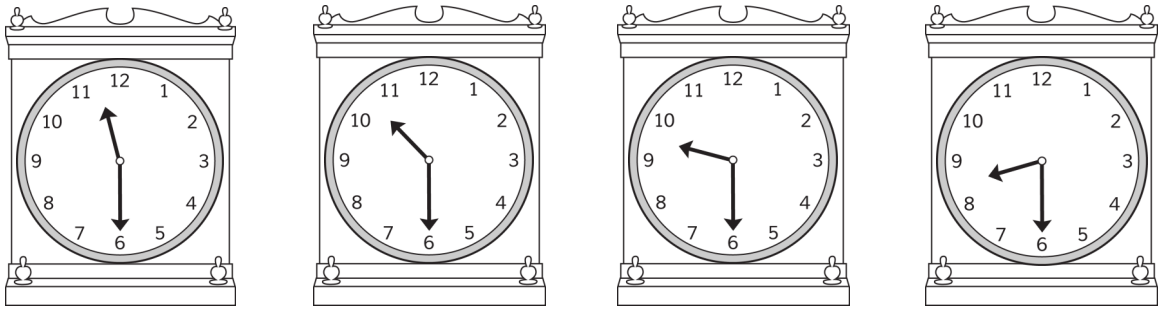

11:30 10:30 9:30 8:30