Name _____

Telling Time to the Half Hour #1 - 12 Alarm Clocks

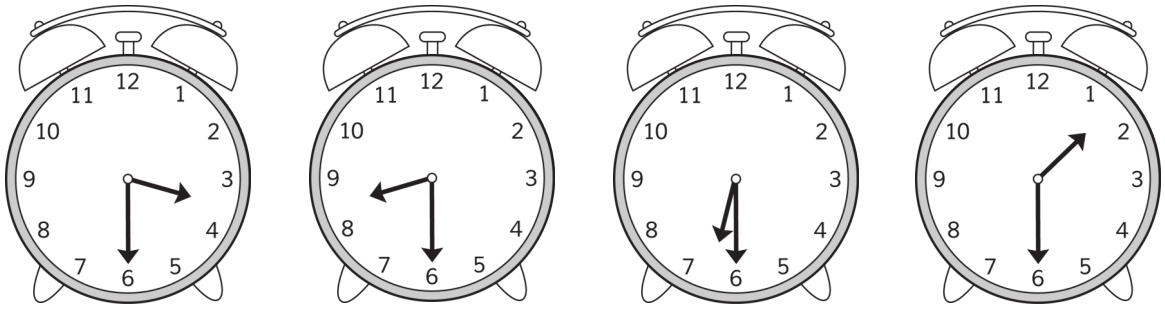

Write the time on the clock faces on the lines.

_____ _____ _____ _____

A WELLSPRING OF WORKSHEETS

FREE PREVIEW

Please Login or Become a Member to download the printable version of this worksheet.

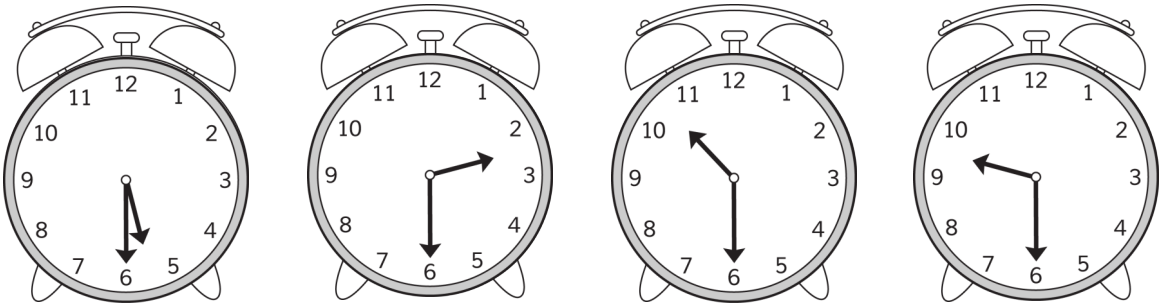

_____ _____ _____ _____

Name _____

Telling Time to the Half Hour #1 - 12 Alarm Clocks

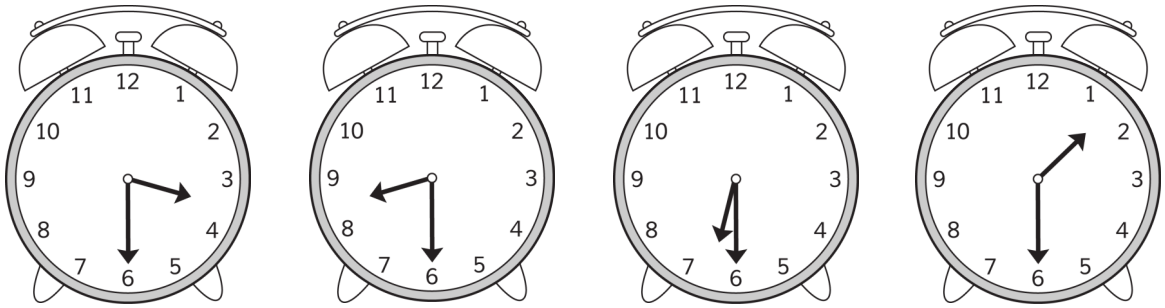

Write the time on the clock faces on the lines. **Answer Sheet**

A WELLSPRING OF WORKSHEETS

FREE PREVIEW

Please Login or Become a Member to download the printable version of this worksheet.

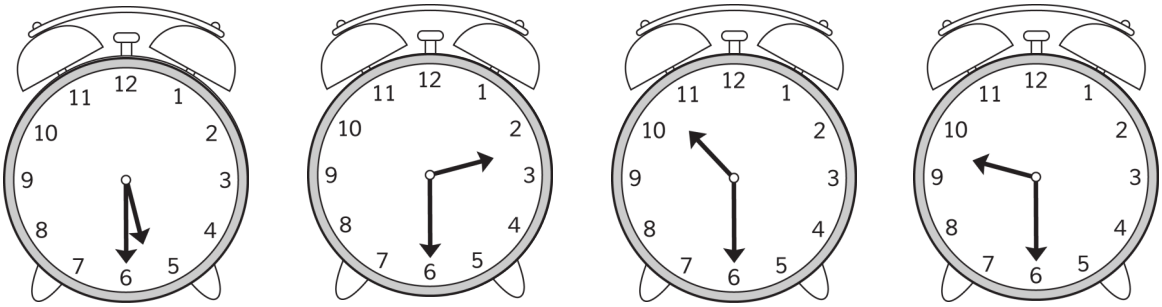

5:30 _____ 2:30 _____ 10:30 _____ 9:30 _____