Name _____

Plane Shapes - Number of Corners and Sides

Write the number of corners and sides for each shape. Color.

Triangle	Square
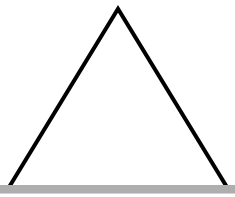	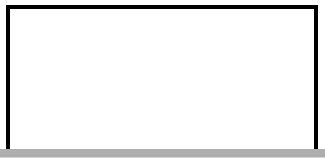
_____ corners _____ sides	_____ corners _____ sides

A WELLSPRING OF WORKSHEETS
FREE PREVIEW
Please Login or Become a Member to download the printable version of this worksheet.

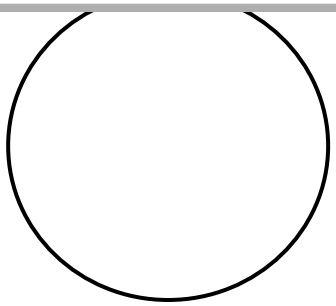

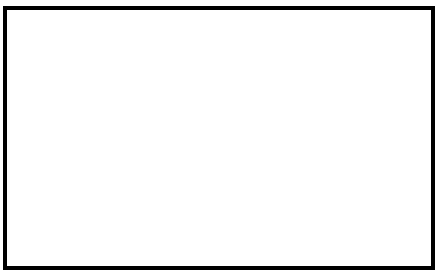