Name _____

Draw the Time to the Half Hour #2 - 16 Table Clocks

Draw the times on the clock faces.

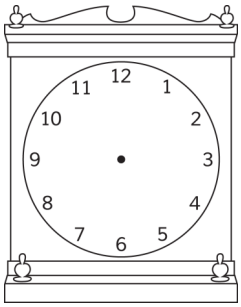

4:30

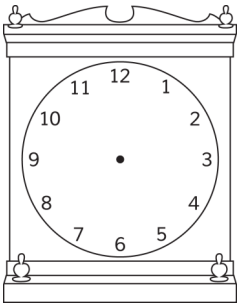

6:30

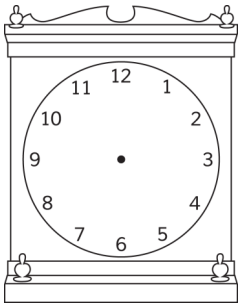

9:30

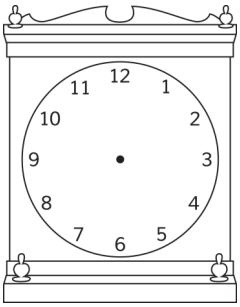

5:30

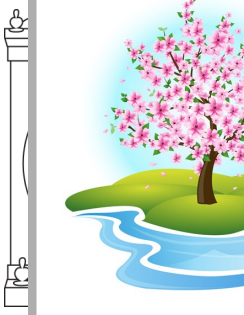

11:30

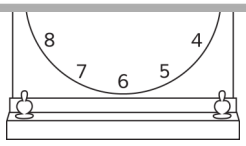

2:30

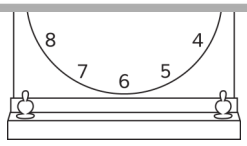

1:30

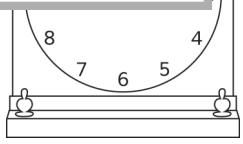

8:30

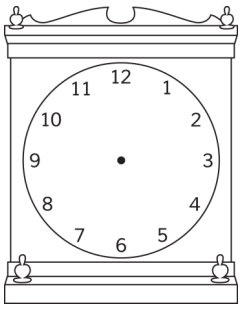

6:30

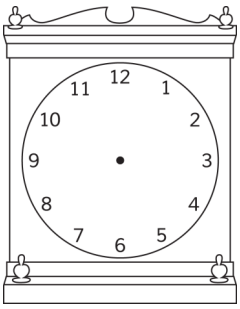

5:30

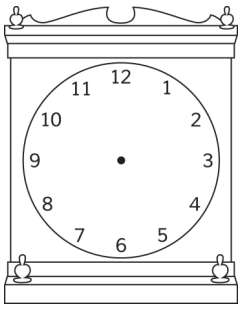

3:30

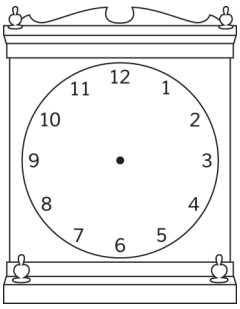

10:30

A WELLSPRING OF WORKSHEETS

FREE PREVIEW

Please Login or Become a Member to download the printable version of this worksheet.

Name _____

Draw the Time to the Half Hour #2 - 16 Table Clocks

Draw the times on the clock faces. **Answer Sheet**

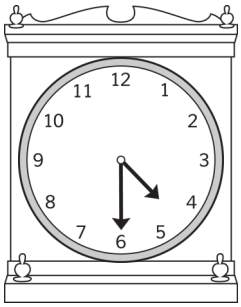

4:30

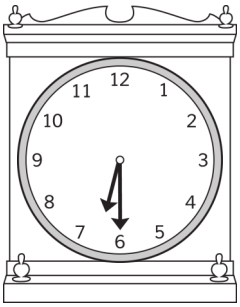

6:30

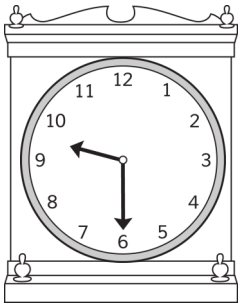

9:30

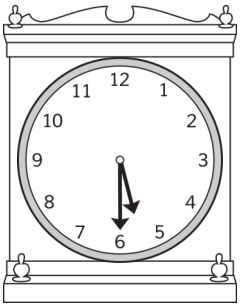

5:30

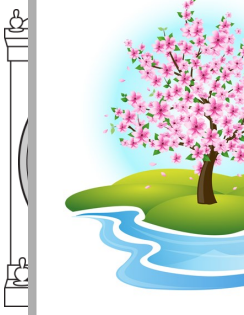

11:30

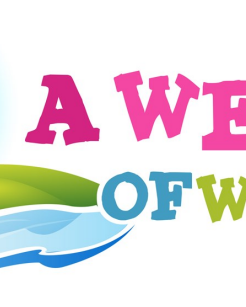

2:30

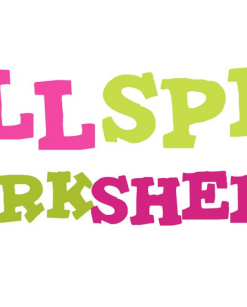

1:30

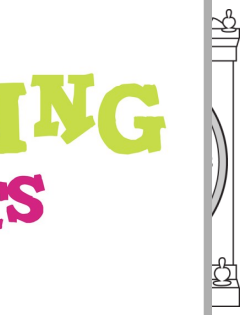

8:30

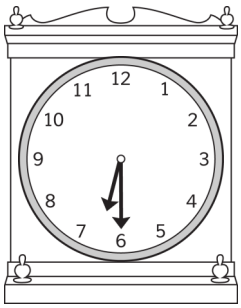

6:30

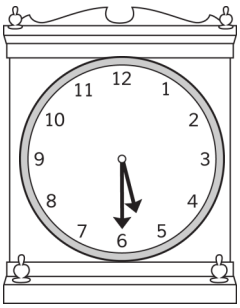

5:30

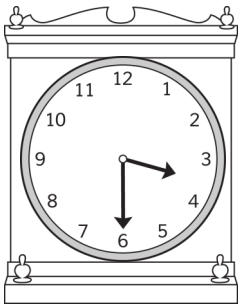

3:30

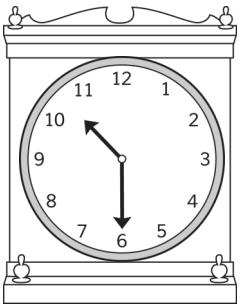

10:30

A WELLSPRING OF WORKSHEETS

FREE PREVIEW

Please Login or Become a Member to download the printable version of this worksheet.