Name _____

Circle Fractions - Create Equal Parts

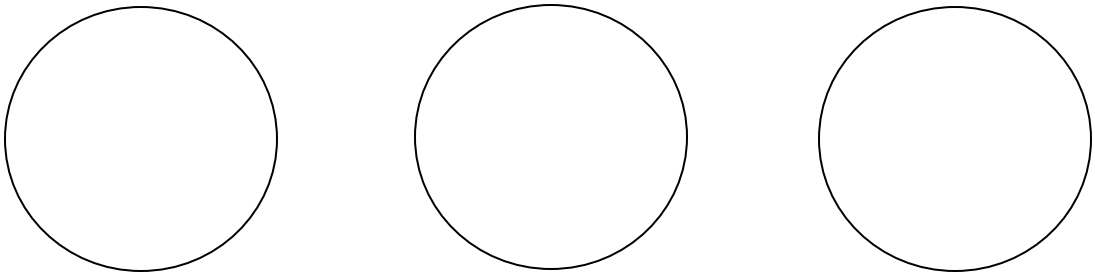

Partition these circles into halves. Use a center dot as a guide.

Partition these circles into thirds. Use a center dot as a guide.

FREE PREVIEW

Please Login or Become a Member to download the printable version of this worksheet.

Par

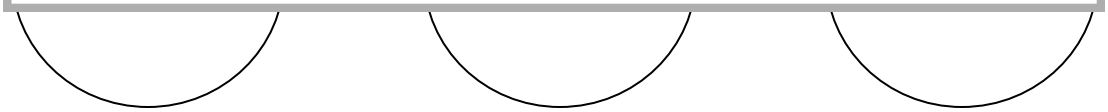

Partition these circles into sixths or eighths. Use a center dot.

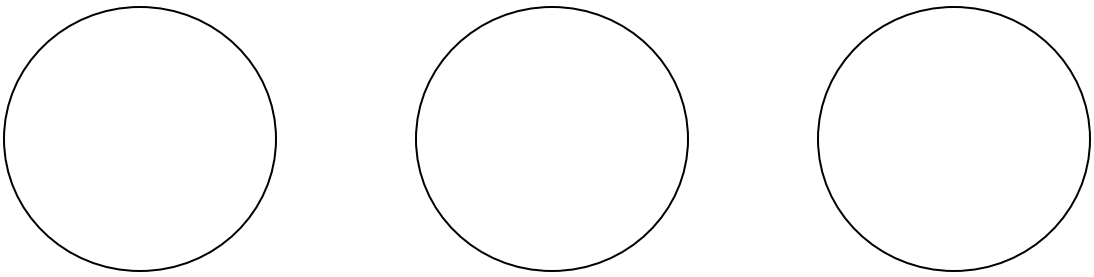

Name _____

Circle Fractions - Create Equal Parts

Answer Sheet

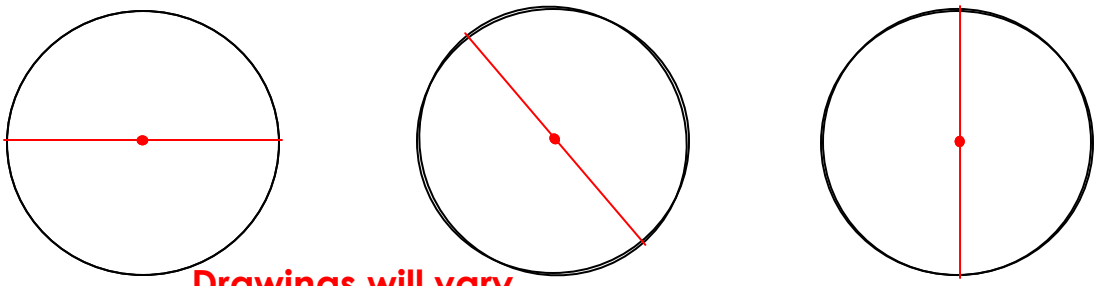

Partition these circles into halves. Use a center dot as a guide.

Drawings will vary.

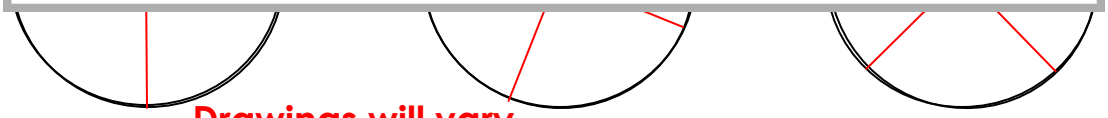

Partition these circles into thirds. Use a center dot as a guide.

FREE PREVIEW

Please Login or Become a Member to download the printable version of this worksheet.

Par

Drawings will vary.

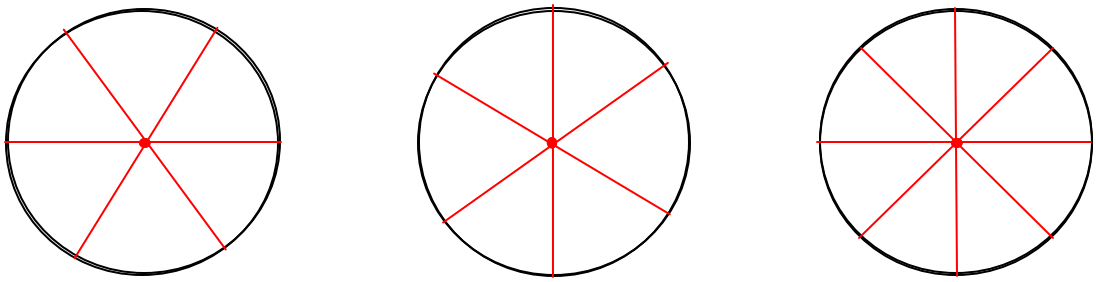

Partition these circles into sixths or eighths. Use a center dot.

Drawings will vary.