Name _____

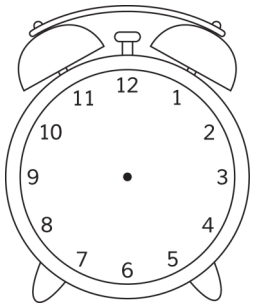

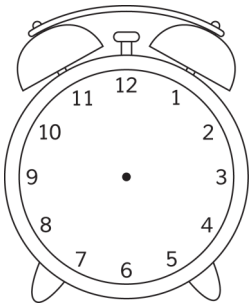

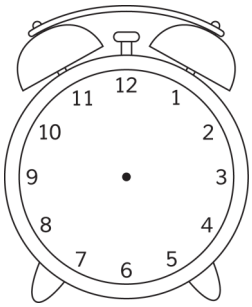

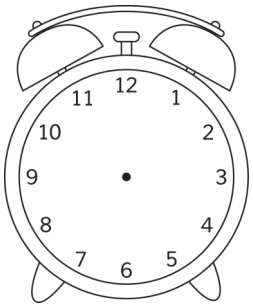

Draw the Time to the Half Hour #3 - 12 Alarm Clocks

Draw the times on the clock faces.

FREE PREVIEW

Please Login or Become a Member to download the printable version of this worksheet.

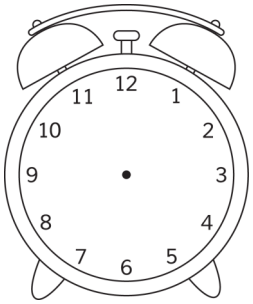

10:30

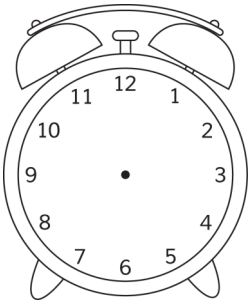

9:30

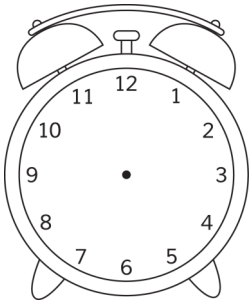

12:30

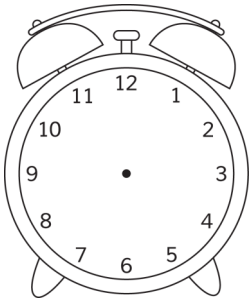

2:30

Name _____

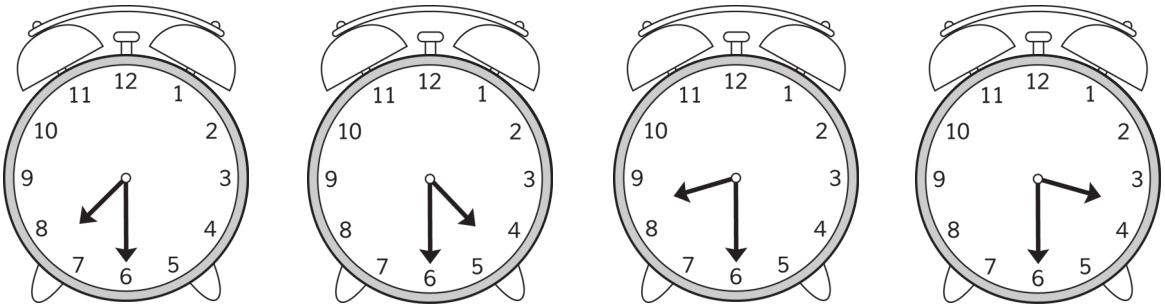

Draw the Time to the Half Hour #3 - 12 Alarm Clocks

Draw the times on the clock faces. **Answer Sheet**

FREE PREVIEW

Please Login or Become a Member to download the printable version of this worksheet.

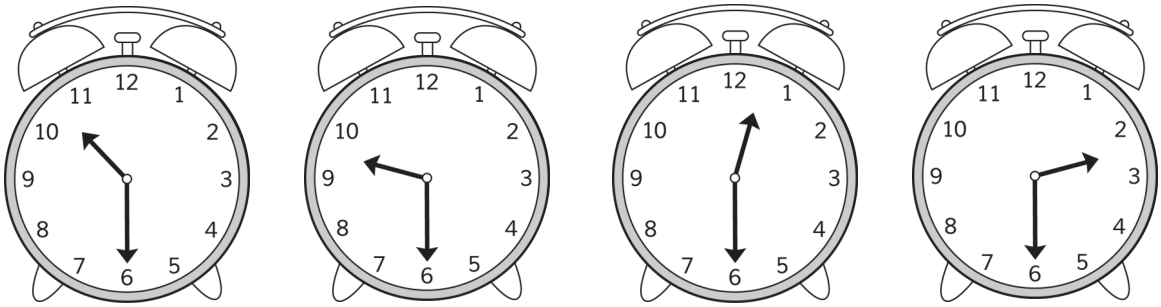

10:30 9:30 12:30 2:30